IELTS Academic Writing Task Sample Paper 29

Q1.

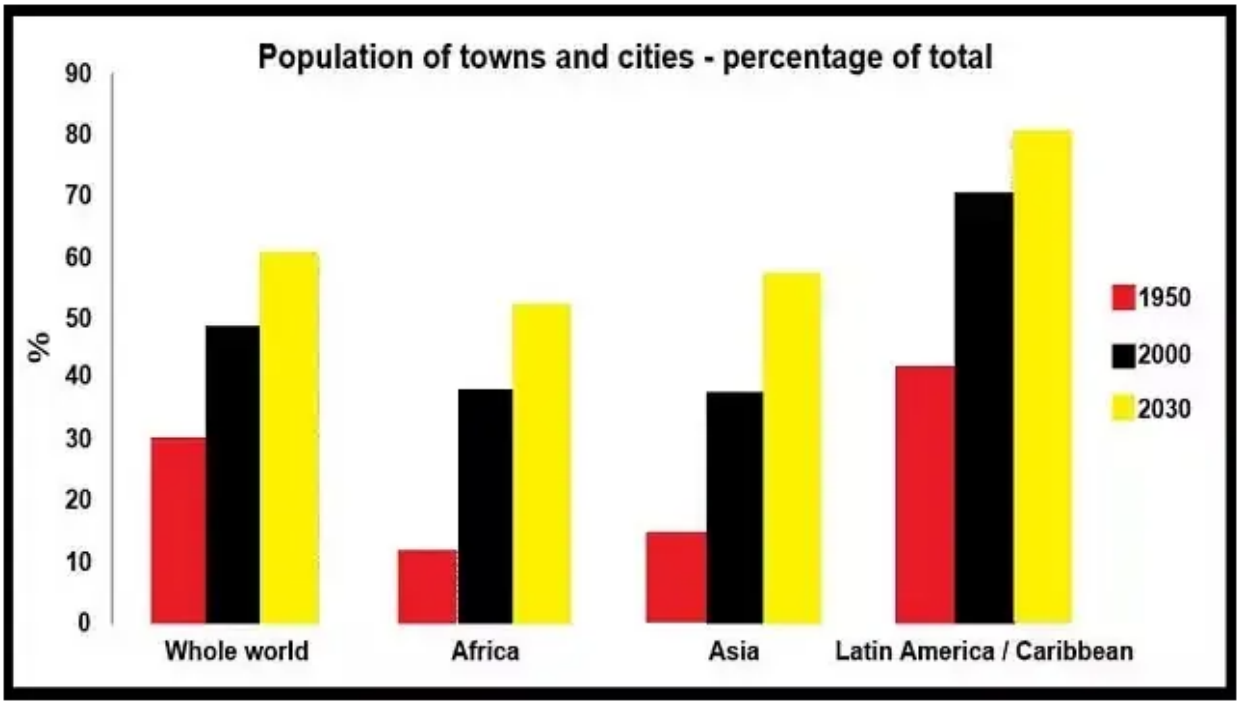

The chart below provides information on urban population growth in certain parts of the world, including projections for the future.

Q2.

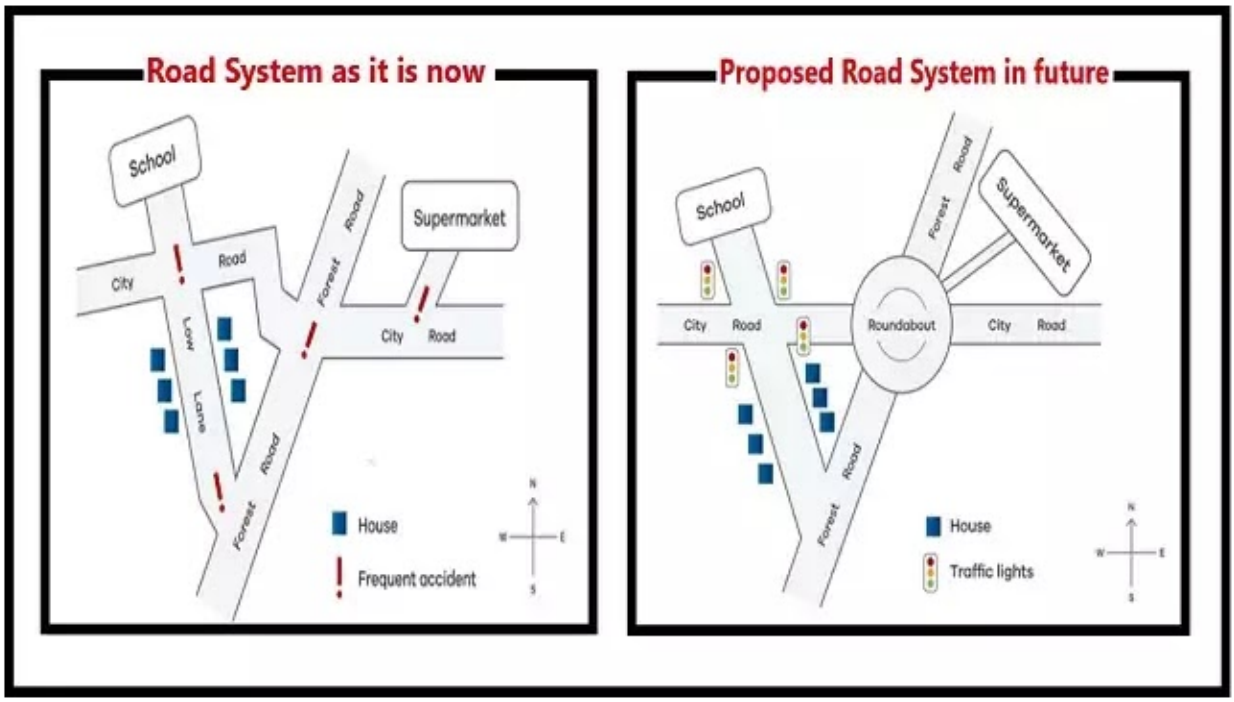

The maps show a road system as it is now and the proposed changes in the future to reduce the number of accidents.

Q3.

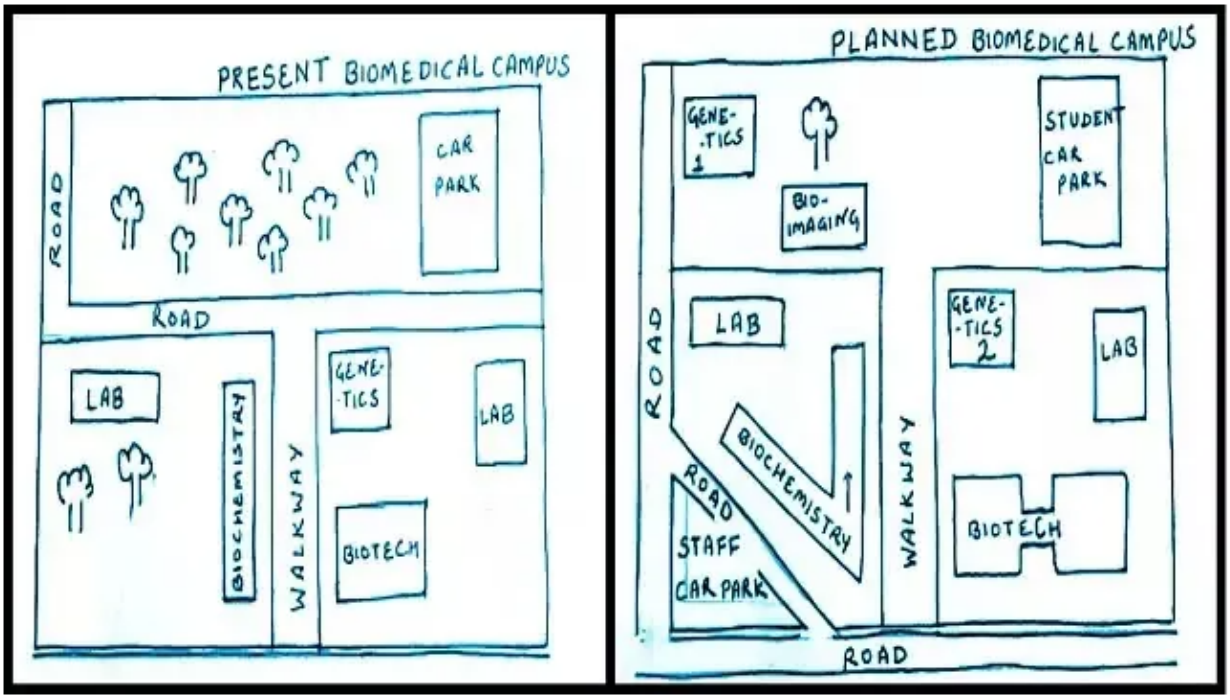

The diagram below shows the present and planned developments in the biomedical campus of a university.

Q4. The table chart describes the changes of people who went for international travel in 1990, 1995, 2000, 2005(million).

1990	1995	2000	2005	Area
448.9	615.2	669.2	693.7	Total
18.2	20.8	26.9	28.7	Africa
80.5	112.5	118.2	113.2	America
60.2	80.3	117.4	135.8	Asia and the pacific
280.2	390.3	393.2	400.2	Europe
9.8	11.3	13.5	15.8	Middle East

Writing Task 2

Q5. Many companies sponsor sports to advertise their products or service. What advantages and disadvantages does this bring for the teams and individuals that these companies sponsor?

Q6. Some people say that the only reason for learning a foreign language is in order to travel to or work in a foreign country. Others say that these are not the only reasons why someone should learn a foreign language. Discuss both these views and give your own opinion.

Q7. countries are becoming more and more simlar because people are able to buy the same products anywhere in the world. Do you think this is a positive or negative development.

Q8. Many people believe that it is important to protect the environment, but they make no effort to protect it themselves.problem/solutions?

Q9. Some parents and teachers agree that the behaviour of children should be strictly controlled. others, however, believe that children should be allowed to do experiment freely . discuss both views and give an opinion