**IELTS Academic Writing Task Sample Paper 33**

**Q1.**

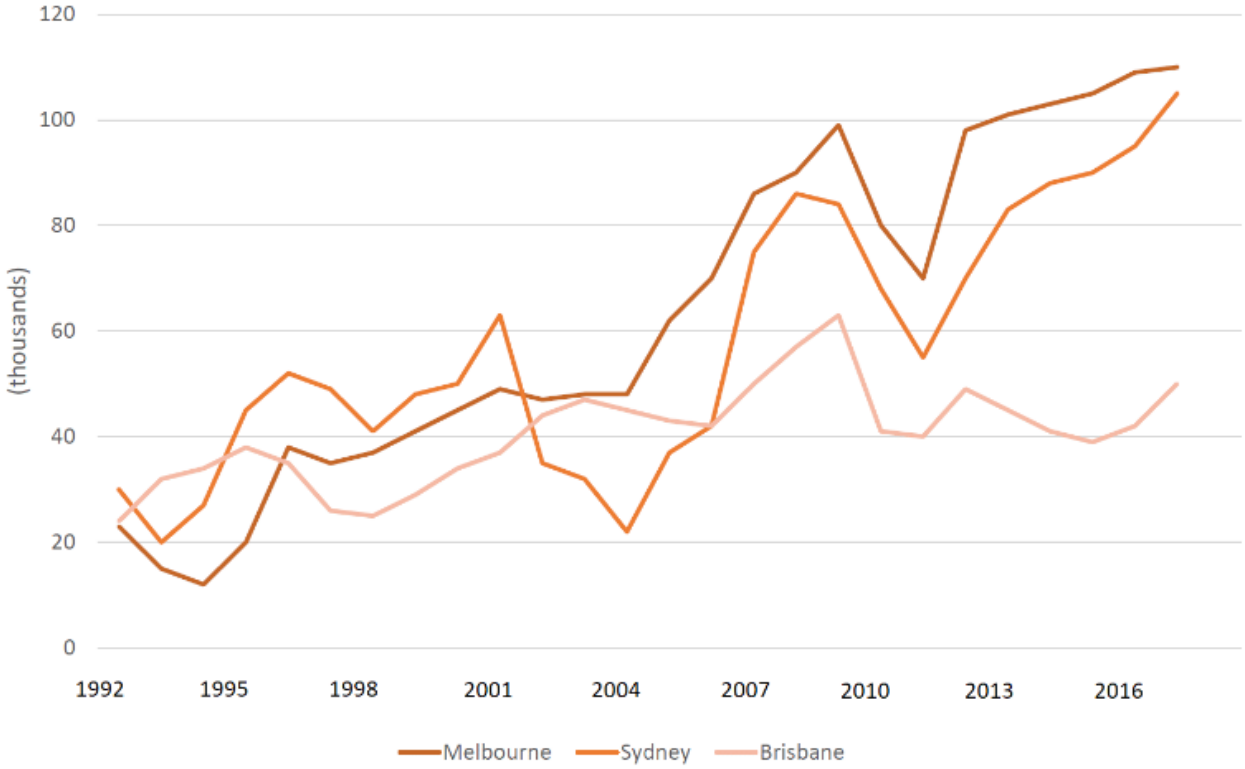

**The chart below gives information about population growth in three major Australian cities from 1992 to 2016.**
**Summarise the information by selecting and reporting the main features and make comparisons where relevant.**

**Q2.**

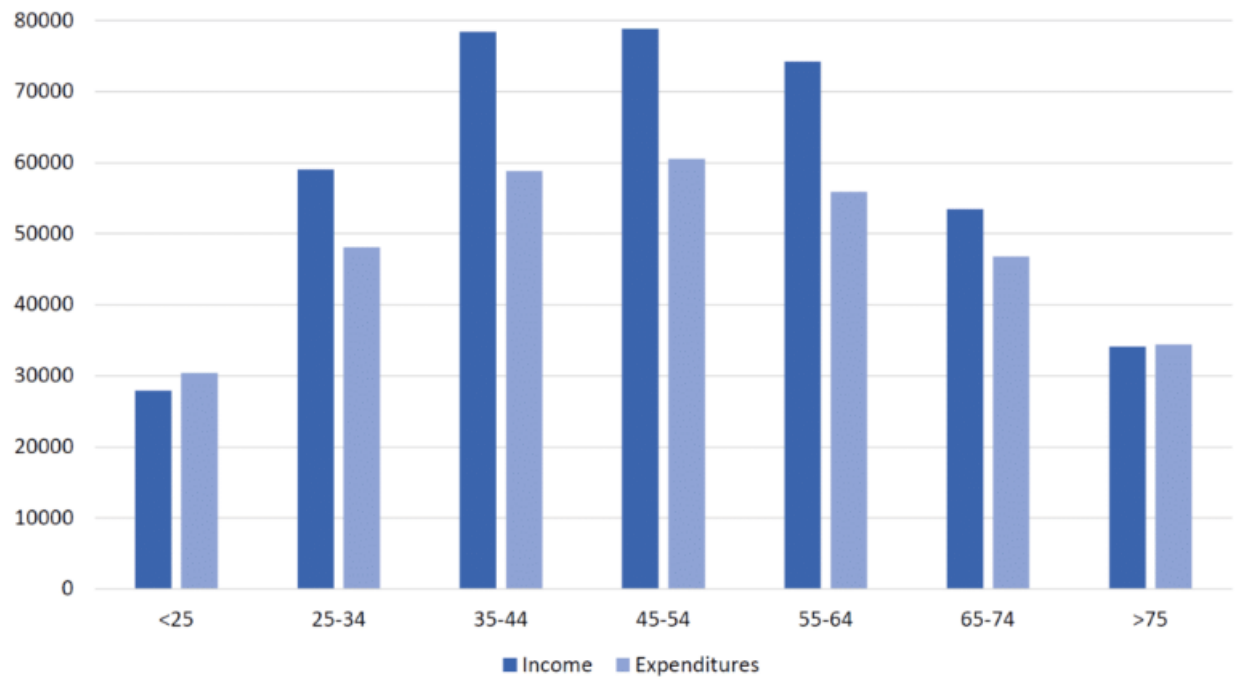

**The chart below gives information about the ratio of income to spending (in dollars) by Americans by age range in 2013.**
**Summarise the information by selecting and reporting the main features and make comparisons where relevant.**

**Q3.**

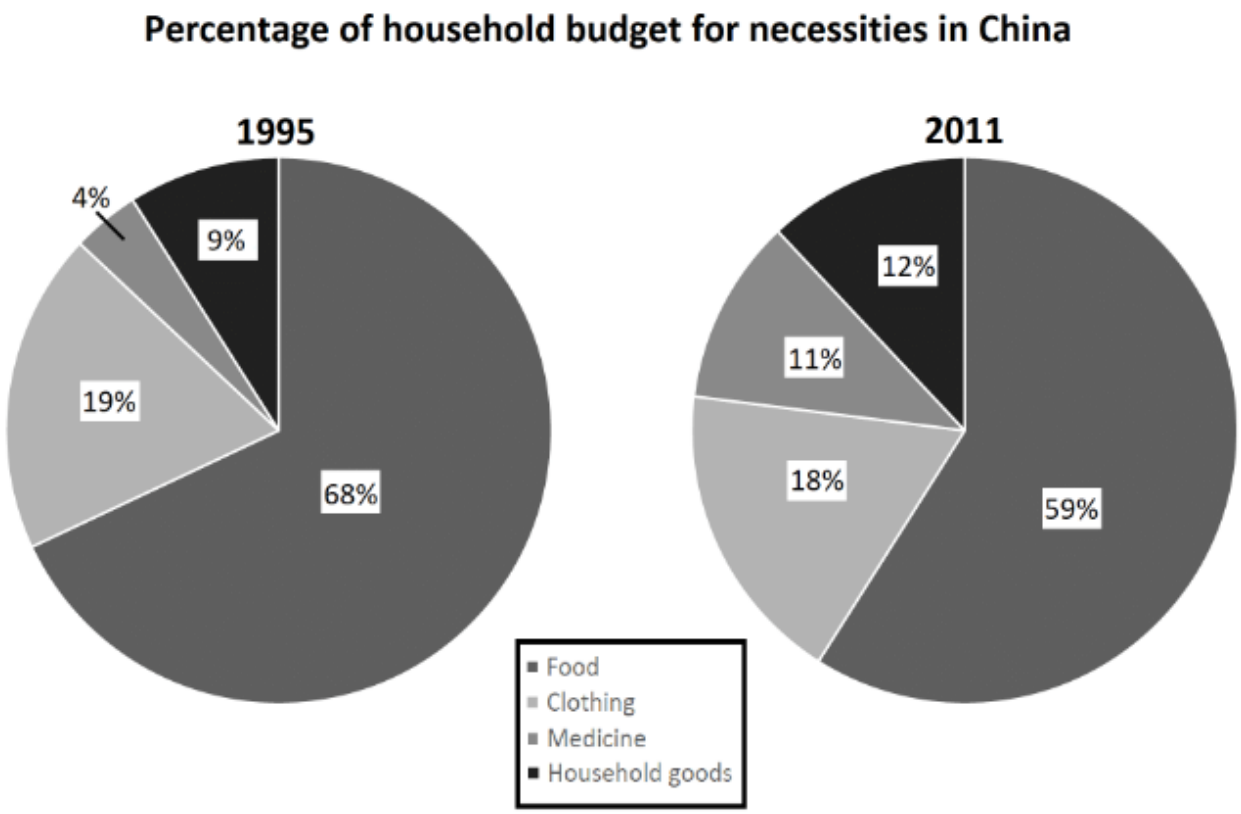

**The chart below gives information about the household percentage of spending on essential goods in China for the years 1995 and 2011**
**Summarise the information by selecting and reporting the main features and make comparisons where relevant.**

**Q4.**

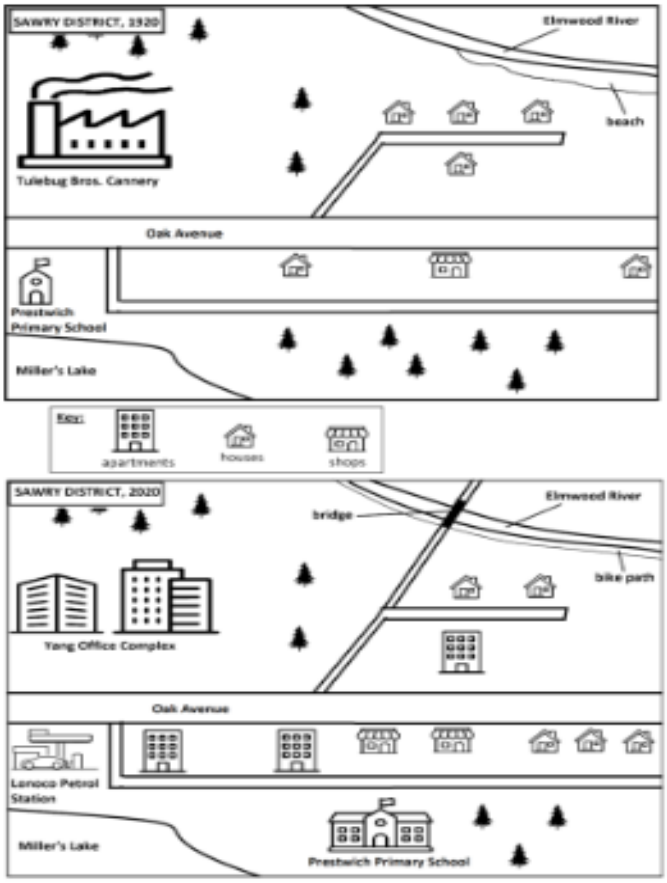

**The diagrams below show changes that have taken place in the Sawry District neighbourhood since 1920.**
**Summarise the information by selecting and reporting the main features and make comparisons where relevant.**

**Q5.**

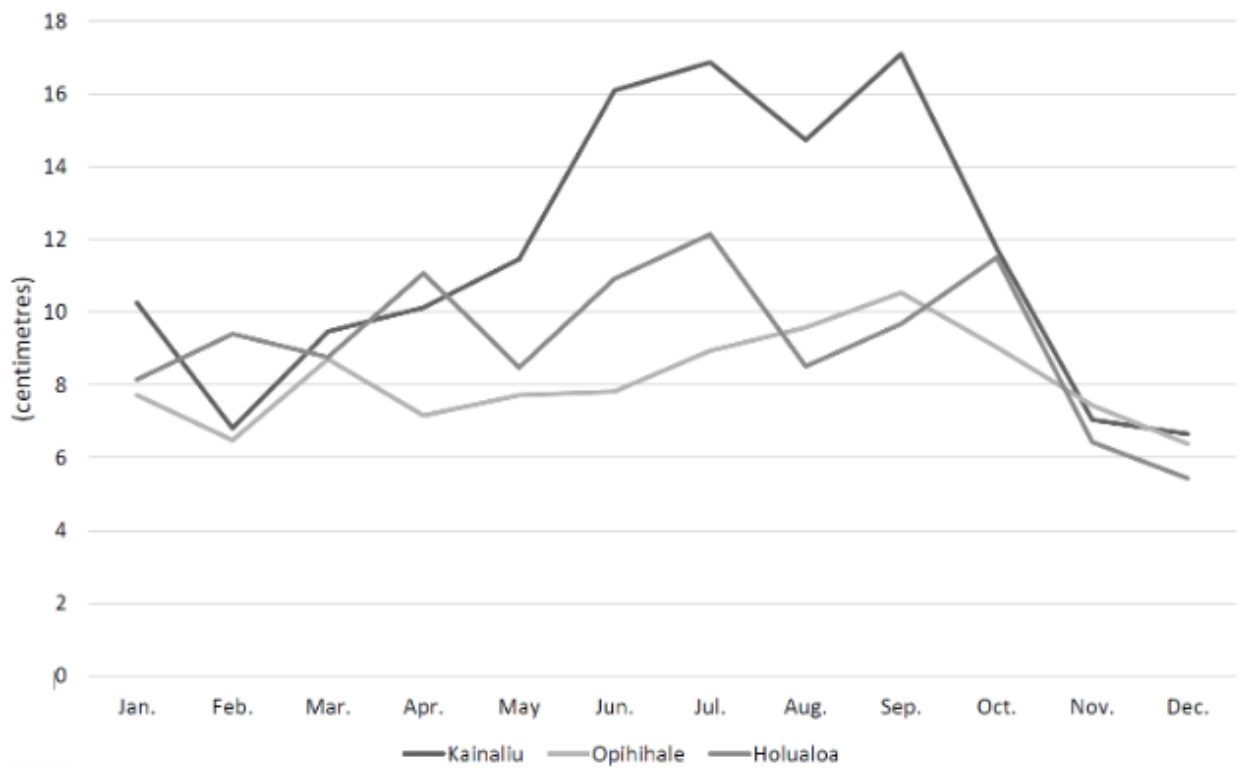

**The graph and table below show the average monthly rainfalls and average annual rainfalls for three towns in the district of Kona in Hawaii for a 30-year period (1971-2000).**
**Summarise the information by selecting and reporting the main features and make comparisons where relevant.**

| TOWN | AVERAGE ANNUAL RAINFALL (1971-2000) |
|---|---|
| Kainaliu | 138.38 |
| Opihihale | 97.53 |
| Holualoa | 110.48 |

**Writing Task 2**

**Q6. Children are facing more pressures nowadays from academic, social and commercial perspectives. What are the causes of these pressures and what measures should be taken to reduce these pressures.**

**Q7. Some people believe it is essential to include physical education classes in the curriculum for all school-age children. Others think that children's time is better spent on more academics subjects. Discuss both views and give your opinion.**

**Q8. some people think that it is fine for professional sportsmen and sportswomen to misbehave on or off the field, as long as they are playing well. Do you agree or disagree with this statement?**

**Q9. In the modern world, it is possible to shop, work and communicate with people via the internet, and live without any face-to-face contact with others. Is it a positive or negative development in your opinion?**

**Q10. Parents should not force their kids to choose a profession. To what extent do you agree?**