# NEET 2023 Question Paper (Code G4)

Test Booklet Code

← Test Booklet No. **ENGLISH**

# G4

**IDA**

This Booklet contains **32** pages, including Rough Page.

Do not open this Test Booklet until you are asked to do so.

***Important Instructions:***

1. The Answer Sheet is inside this Test Booklet. When you are directed to open the Test Booklet, take out the Answer Sheet and fill in the particulars on ORIGINAL Copy carefully with **blue/black** ball point pen only.
2. The test is of **3 hours 20 minutes** duration and the Test Booklet contains **200** multiple-choice questions (four options with a single correct answer) from **Physics, Chemistry and Biology (Botany and Zoology). 50** questions in each subject are divided into **two Sections (A and B)** as per details given below:
   (a) **Section A** shall consist of **35 (Thirty-five)** Questions in each subject (Question Nos – 1 to 35, 51 to 85, 101 to 135 and 151 to 185). All questions are compulsory.
   (b) **Section B** shall consist of **15 (Fifteen)** questions in each subject (Question Nos – 36 to 50, 86 to 100, 136 to 150 and 186 to 200). In Section B, a candidate needs to **attempt any 10 (Ten)** questions out of **15 (Fifteen)** in each subject.
   **Candidates are advised to read all 15 questions in each subject of Section B** before they start attempting the question paper. In the event of a candidate attempting more than ten questions, **the first ten questions answered by the candidate shall be evaluated.**
3. Each question carries **4** marks. For each correct response, the candidate will get **4** marks. For each incorrect response, **one** mark will be deducted from the total scores. **The maximum marks are 720.**
4. Use **Blue/Black Ball Point Pen only** for writing particulars on this page/marking responses on Answer Sheet.
5. Rough work is to be done in the space provided for this purpose in the Test Booklet only.
6. On completion of the test, the candidate **must hand over the Answer Sheet (ORIGINAL and OFFICE Copy) to the Invigilator** before leaving the Room/Hall. The candidates are allowed to take away this Test Booklet with them.
7. **The CODE for this Booklet is G4. Make sure that the CODE printed on the Original Copy of the Answer Sheet is the same as that on this Test Booklet.** In case of discrepancy, the candidate should immediately report the matter to the Invigilator for replacement of both the Test Booklet and the Answer Sheet.
8. The candidates should ensure that the Answer Sheet is not folded. Do not make any stray marks on the Answer Sheet. Do not write your Roll No. anywhere else except in the specified space in the Test Booklet/Answer Sheet.
9. Use of white fluid for correction is **NOT** permissible on the Answer Sheet.
10. Each candidate must show on-demand his/her Admit Card to the Invigilator.
11. No candidate, without special permission of the centre Superintendent or Invigilator, would leave his/her seat.
12. The candidates should not leave the Examination Hall without handing over their Answer Sheet to the Invigilator on duty and sign (with time) the Attendance Sheet **twice. Cases, where a candidate has not signed the Attendance Sheet second time, will be deemed not to have handed over the Answer Sheet and dealt with as an Unfair Means case.**
13. Use of Electronic/Manual Calculator is prohibited.
14. The candidates are governed by all Rules and Regulations of the examination with regard to their conduct in the Examination Room/Hall. All cases of unfair means will be dealt with as per the Rules and Regulations of this examination.
15. **No part of the Test Booklet and Answer Sheet shall be detached under any circumstances.**
16. The candidates will write the Correct Test Booklet Code as given in the Test Booklet/Answer Sheet in the Attendance Sheet.
17. Compensatory time of one hour five minutes will be provided for the examination of three hours and 20 minutes duration, whether such candidate (having a physical limitation to write) uses the facility of Scribe or not.

Name of the Candidate (in Capitals): _____

Roll Number : In figures _____

: In words _____

Centre of Examination (in Capitals): _____

Candidate's Signature: _____ Invigilator's Signature: _____

Facsimile signature stamp of Centre Superintendent



collegedunia.com
India's largest Student Review Platform

## Physics : Section-A (Q. No. 1 to 35)

**1** For Young's double slit experiment, two statements are given below:

**Statement I :** If screen is moved away from the plane of slits, angular separation of the fringes remains constant.

**Statement II :** If the monochromatic source is replaced by another monochromatic source of larger wavelength, the angular separation of fringes decreases.

In the light of the above statements, choose the *correct* answer from the options given below:

(1) **Statement I** is false but **Statement II** is true.

(2) Both **Statement I** and **Statement II** are true.

(3) Both **Statement I** and **Statement II** are false.

(4) **Statement I** is true but **Statement II** is false.

**2** The ratio of frequencies of fundamental harmonic produced by an open pipe to that of closed pipe having the same length is :

(1) 3 : 1 (2) 1 : 2

(3) 2 : 1 (4) 1 : 3

**3** The ratio of radius of gyration of a solid sphere of mass $M$ and radius $R$ about its own axis to the radius of gyration of the thin hollow sphere of same mass and radius about its axis is :

(1) 5 : 2 (2) 3 : 5

(3) 5 : 3 (4) 2 : 5

**4** An ac source is connected to a capacitor C. Due to decrease in its operating frequency :

(1) capacitive reactance remains constant

(2) capacitive reactance decreases.

(3) displacement current increases.

(4) displacement current decreases.

**5** In hydrogen spectrum, the shortest wavelength in the Balmer series is $\lambda$. The shortest wavelength in the Bracket series is :

(1) $16\lambda$ (2) $2\lambda$

(3) $4\lambda$ (4) $9\lambda$

**6** Resistance of a carbon resistor determined from colour codes is $(22000 \pm 5\%)\,\Omega$. The colour of third band must be :

(1) Yellow (2) Red

(3) Green (4) Orange

**7** A vehicle travels half the distance with speed $\vartheta$ and the remaining distance with speed $2\vartheta$. Its average speed is:

(1) $\frac{3\vartheta}{4}$ (2) $\frac{\vartheta}{3}$

(3) $\frac{2\vartheta}{3}$ (4) $\frac{4\vartheta}{3}$

**8** The potential energy of a long spring when stretched by 2 cm is U. If the spring is stretched by 8 cm, potential energy stored in it will be :

(1) 16U (2) 2U

(3) 4U (4) 8U

**9** A bullet is fired from a gun at the speed of $280\ \text{m s}^{-1}$ in the direction 30° above the horizontal. The maximum height attained by the bullet is $\left(g = 9.8\ \text{m s}^{-2},\ \sin 30° = 0.5\right)$ :

(1) 3000 m (2) 2800 m

(3) 2000 m (4) 1000 m



collegedunia.com
India's largest Student Review Platform

**10** The half life of a radioactive substance is 20 minutes. In how much time, the activity of substance drops to $\left(\frac{1}{16}\right)^{th}$ of its initial value?

(1) 80 minutes (2) 20 minutes
(3) 40 minutes (4) 60 minutes

**11** The net magnetic flux through any closed surface is :

(1) Negative (2) Zero
(3) Positive (4) Infinity

**12** A metal wire has mass $(0.4 \pm 0.002)$ g, radius $(0.3 \pm 0.001)$ mm and length $(5 \pm 0.02)$ cm. The maximum possible percentage error in the measurement of density will nearly be:

(1) 1.4% (2) 1.2%
(3) 1.3% (4) 1.6%

**13** The angular acceleration of a body, moving along the circumference of a circle, is :

(1) along the axis of rotation
(2) along the radius, away from centre
(3) along the radius towards the centre
(4) along the tangent to its position

**14** The magnetic energy stored in an inductor of inductance $4\ \mu H$ carrying a current of 2 A is :

(1) $8\ \mu J$ (2) $4\ \mu J$
(3) $4\ mJ$ (4) $8\ mJ$

**15** A full wave rectifier circuit consists of two p-n junction diodes, a centre-tapped transformer, capacitor and a load resistance. Which of these components remove the ac ripple from the rectified output?

(1) Load resistance
(2) A centre-tapped transformer
(3) p-n junction diodes
(4) Capacitor

**16** A football player is moving southward and suddenly turns eastward with the same speed to avoid an opponent. The force that acts on the player while turning is :

(1) along south-west
(2) along eastward
(3) along northward
(4) along north-east

**17** The work functions of Caesium (Cs), Potassium (K) and Sodium (Na) are $2.14\ eV$, $2.30\ eV$ and $2.75\ eV$ respectively. If incident electromagnetic radiation has an incident energy of $2.20\ eV$, which of these photosensitive surfaces may emit photoelectrons?

(1) Na only
(2) Cs only
(3) Both Na and K
(4) K only

**18** If $\oint_s \vec{E} \cdot \vec{dS} = 0$ over a surface, then :

(1) the electric field inside the surface is necessarily uniform.
(2) the number of flux lines entering the surface must be equal to the number of flux lines leaving it.
(3) the magnitude of electric field on the surface is constant.
(4) all the charges must necessarily be inside the surface.



collegedunia.com
India's largest Student Review Platform

**19** Given below are two statements:

**Statement I :** Photovoltaic devices can convert optical radiation into electricity.

**Statement II :** Zener diode is designed to operate under reverse bias in breakdown region.

In the light of the above statements, choose the ***most appropriate*** answer from the options given below :

(1) **Statement I** is incorrect but **Statement II** is correct.

(2) Both **Statement I** and **Statement II** are correct.

(3) Both **Statement I** and **Statement II** are incorrect.

(4) **Statement I** is correct but **Statement II** is incorrect.

**20** In a plane electromagnetic wave travelling in free space, the electric field component oscillates sinusoidally at a frequency of $2.0\times10^{10}$ Hz and amplitude $48\ \mathrm{V\,m^{-1}}$. Then the amplitude of oscillating magnetic field is : (Speed of light in free space = $3 \times 10^8$ m s$^{-1}$)

(1) $1.6\times10^{-6}$ T (2) $1.6\times10^{-9}$ T

(3) $1.6\times10^{-8}$ T (4) $1.6\times10^{-7}$ T

**21** The temperature of a gas is –50° C. To what temperature the gas should be heated so that the rms speed is increased by 3 times?

(1) 223 K (2) 669° C

(3) 3295° C (4) 3097 K

**22**

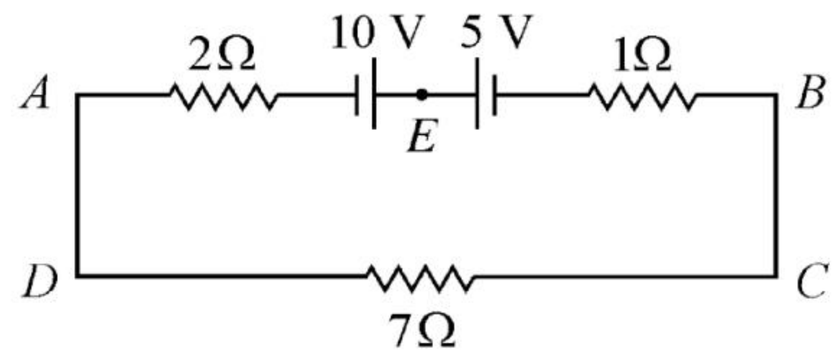

The magnitude and direction of the current in the following circuit is

(1) 1.5 A from $B$ to $A$ through $E$

(2) 0.2 A from $B$ to $A$ through $E$

(3) 0.5 A from $A$ to $B$ through $E$

(4) $\frac{5}{9}$ A from $A$ to $B$ through $E$

**23** An electric dipole is placed at an angle of 30° with an electric field of intensity $2\times10^5\ \mathrm{N\,C^{-1}}$. It experiences a torque equal to 4 N m. Calculate the magnitude of charge on the dipole, if the dipole length is 2 cm.

(1) 2 mC (2) 8 mC

(3) 6 mC (4) 4 mC

**24** Let a wire be suspended from the ceiling (rigid support) and stretched by a weight $W$ attached at its free end. The longitudinal stress at any point of cross-sectional area $A$ of the wire is :

(1) Zero (2) $2W/A$

(3) $W/A$ (4) $W/2A$

**25**

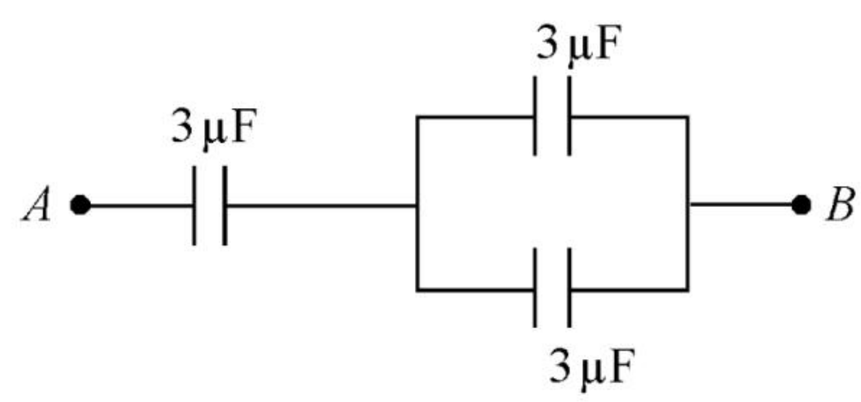

The equivalent capacitance of the system shown in the following circuit is :

(1) 9 μF (2) 2 μF

(3) 3 μF (4) 6 μF



collegedunia
India's largest Student Review Platform

**26** The venturi-meter works on :

(1) The principle of perpendicular axes
(2) Huygen's principle
(3) Bernoulli's principle
(4) The principle of parallel axes

**27** A 12 V, 60 W lamp is connected to the secondary of a step down transformer, whose primary is connected to ac mains of 220 V. Assuming the transformer to be ideal, what is the current in the primary winding?

(1) 0.37 A (2) 0.27 A
(3) 2.7 A (4) 3.7 A

**28** In a series *LCR* circuit, the inductance $L$ is 10 mH, capacitance $C$ is $1\ \mu F$ and resistance $R$ is $100\ \Omega$. The frequency at which resonance occurs is :

(1) 1.59 kHz (2) 15.9 rad/s
(3) 15.9 kHz (4) 1.59 rad/s

**29** Two bodies of mass $m$ and $9m$ are placed at a distance $R$. The gravitational potential on the line joining the bodies where the gravitational field equals zero, will be ($G$ = gravitational constant) :

(1) $-\frac{20\,Gm}{R}$ (2) $-\frac{8\,Gm}{R}$

(3) $-\frac{12\,Gm}{R}$ (4) $-\frac{16\,Gm}{R}$

**30** Light travels a distance $x$ in time $t_1$ in air and $10x$ in time $t_2$ in another denser medium. What is the critical angle for this medium?

(1) $\sin^{-1}\left(\frac{10\,t_1}{t_2}\right)$ (2) $\sin^{-1}\left(\frac{t_2}{t_1}\right)$

(3) $\sin^{-1}\left(\frac{10\,t_2}{t_1}\right)$ (4) $\sin^{-1}\left(\frac{t_1}{10\,t_2}\right)$

**31** The amount of energy required to form a soap bubble of radius 2 cm from a soap solution is nearly : (surface tension of soap solution = $0.03\ N\ m^{-1}$)

(1) $50.1\times10^{-4}$ J (2) $30.16\times10^{-4}$ J
(3) $5.06\times10^{-4}$ J (4) $3.01\times10^{-4}$ J

**32** The minimum wavelength of $X$-rays produced by an electron accelerated through a potential difference of $V$ volts is proportional to:

(1) $V^2$ (2) $\sqrt{V}$

(3) $\frac{1}{V}$ (4) $\frac{1}{\sqrt{V}}$

**33**

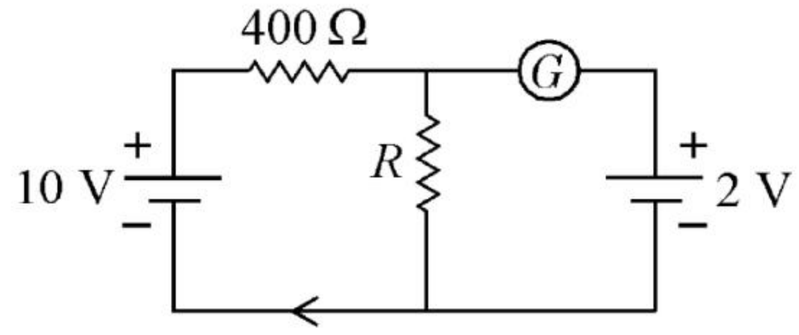

If the galvanometer $G$ does not show any deflection in the circuit shown, the value of $R$ is given by :

(1) $400\ \Omega$ (2) $200\ \Omega$
(3) $50\ \Omega$ (4) $100\ \Omega$

**34** A Carnot engine has an efficiency of 50% when its source is at a temperature 327° C. The temperature of the sink is :

(1) 200° C (2) 27° C
(3) 15° C (4) 100° C

**35** The errors in the measurement which arise due to unpredictable fluctuations in temperature and voltage supply are :

(1) Random errors
(2) Instrumental errors
(3) Personal errors
(4) Least count errors



collegedunia
India's largest Student Review Platform

**Physics : Section-B (Q. No. 36 to 50)**

**36** A wire carrying a current $I$ along the positive $x$-axis has length $L$. It is kept in a magnetic field $\vec{B} = (2\hat{i} + 3\hat{j} - 4\hat{k})$ T. The magnitude of the magnetic force acting on the wire is :

(1) $\sqrt{3}\,IL$ (2) $3\,IL$

(3) $\sqrt{5}\,IL$ (4) $5\,IL$

**37**

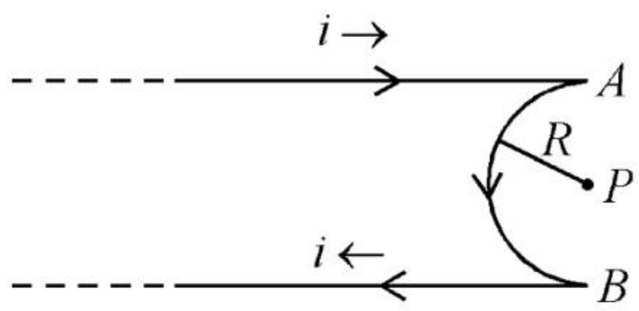

A very long conducting wire is bent in a semi-circular shape from $A$ to $B$ as shown in figure. The magnetic field at point $P$ for steady current configuration is given by :

(1) $\frac{\mu_0 i}{4R}\left[1-\frac{2}{\pi}\right]$ pointed into the page

(2) $\frac{\mu_0 i}{4R}$ pointed into the page

(3) $\frac{\mu_0 i}{4R}$ pointed away from the page

(4) $\frac{\mu_0 i}{4R}\left[1-\frac{2}{\pi}\right]$ pointed away from page

**38** A bullet from a gun is fired on a rectangular wooden block with velocity $u$. When bullet travels 24 cm through the block along its length horizontally, velocity of bullet becomes $\frac{u}{3}$. Then it further penetrates into the block in the same direction before coming to rest exactly at the other end of the block. The total length of the block is :

(1) 30 cm (2) 27 cm

(3) 24 cm (4) 28 cm

**39**

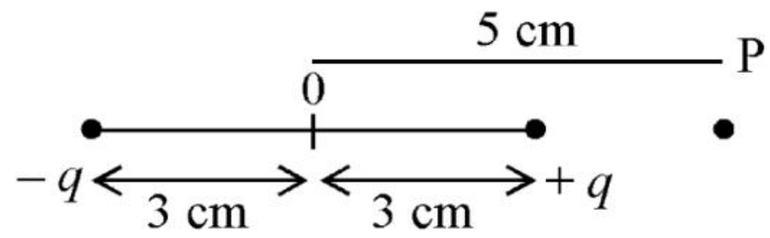

An electric dipole is placed as shown in the figure.

The electric potential (in $10^2$ V) at point P due to the dipole is ($\epsilon_0$ = permittivity of free space and $\frac{1}{4\pi\epsilon_0} = K$):

(1) $\left(\frac{8}{3}\right)qK$ (2) $\left(\frac{3}{8}\right)qK$

(3) $\left(\frac{5}{8}\right)qK$ (4) $\left(\frac{8}{5}\right)qK$

**40**

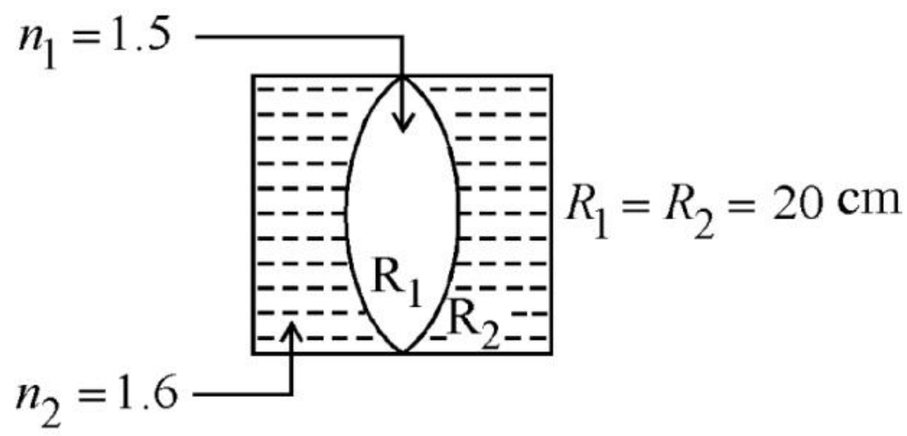

In the figure shown here, what is the equivalent focal length of the combination of lenses (Assume that all layers are thin)?

(1) – 50 cm (2) 40 cm

(3) – 40 cm (4) – 100 cm

**41** A satellite is orbiting just above the surface of the earth with period $T$. If $d$ is the density of the earth and $G$ is the universal constant of gravitation, the quantity $\frac{3\pi}{Gd}$ represents :

(1) $\sqrt{T}$ (2) $T$

(3) $T^2$ (4) $T^3$

**42** 10 resistors, each of resistance $R$ are connected in series to a battery of emf $E$ and negligible internal resistance. Then those are connected in parallel to the same battery, the current is increased $n$ times. The value of $n$ is :

(1) 1000 (2) 10

(3) 100 (4) 1



collegedunia.com
India's largest Student Review Platform

**43** A horizontal bridge is built across a river. A student standing on the bridge throws a small ball vertically upwards with a velocity $4\ \text{m s}^{-1}$. The ball strikes the water surface after $4\ \text{s}$. The height of bridge above water surface is (Take $g = 10\ \text{m s}^{-2}$) :

(1) 68 m (2) 56 m
(3) 60 m (4) 64 m

**44** Two thin lenses are of same focal lengths ($f$), but one is convex and the other one is concave. When they are placed in contact with each other, the equivalent focal length of the combination will be :

(1) Infinite (2) Zero
(3) $f/4$ (4) $f/2$

**45** The radius of inner most orbit of hydrogen atom is $5.3\times10^{-11}$ m. What is the radius of third allowed orbit of hydrogen atom?

(1) 4.77 Å (2) 0.53 Å
(3) 1.06 Å (4) 1.59 Å

**46** The resistance of platinum wire at 0°C is $2\Omega$ and $6.8\Omega$ at 80°C. The temperature coefficient of resistance of the wire is :

(1) $3\times10^{-1}\ °C^{-1}$ (2) $3\times10^{-4}\ °C^{-1}$
(3) $3\times10^{-3}\ °C^{-1}$ (4) $3\times10^{-2}\ °C^{-1}$

**47**

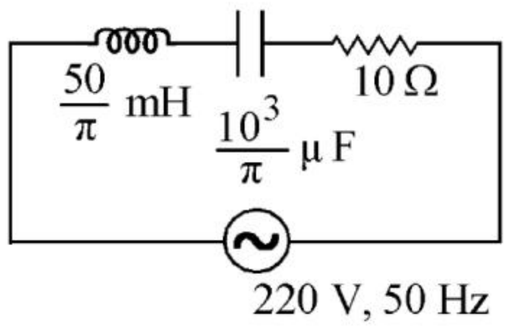

The net impedance of circuit (as shown in figure) will be :

(1) $25\ \Omega$ (2) $10\sqrt{2}\ \Omega$
(3) $15\ \Omega$ (4) $5\sqrt{5}\ \Omega$

**48** Calculate the maximum acceleration of a moving car so that a body lying on the floor of the car remains stationary. The coefficient of static friction between the body and the floor is 0.15 ($g = 10\ \text{m s}^{-2}$).

(1) $50\ \text{m s}^{-2}$ (2) $1.2\ \text{m s}^{-2}$
(3) $150\ \text{m s}^{-2}$ (4) $1.5\ \text{m s}^{-2}$

**49**

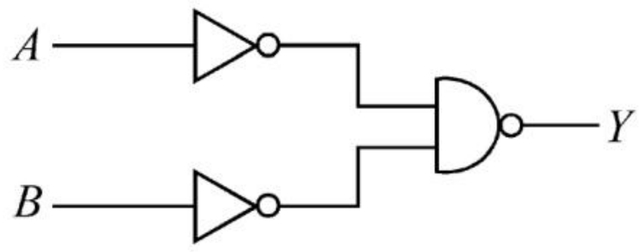

For the following logic circuit, the truth table is:

(1)

| A | B | Y |
|---|---|---|
| 0 | 0 | 0 |
| 0 | 1 | 0 |
| 1 | 0 | 0 |
| 1 | 1 | 1 |

(2)

| A | B | Y |
|---|---|---|
| 0 | 0 | 1 |
| 0 | 1 | 1 |
| 1 | 0 | 1 |
| 1 | 1 | 0 |

(3)

| A | B | Y |
|---|---|---|
| 0 | 0 | 0 |
| 0 | 1 | 1 |
| 1 | 0 | 1 |
| 1 | 1 | 1 |

(4)

| A | B | Y |
|---|---|---|
| 0 | 0 | 1 |
| 0 | 1 | 0 |
| 1 | 0 | 1 |
| 1 | 1 | 0 |

**50**

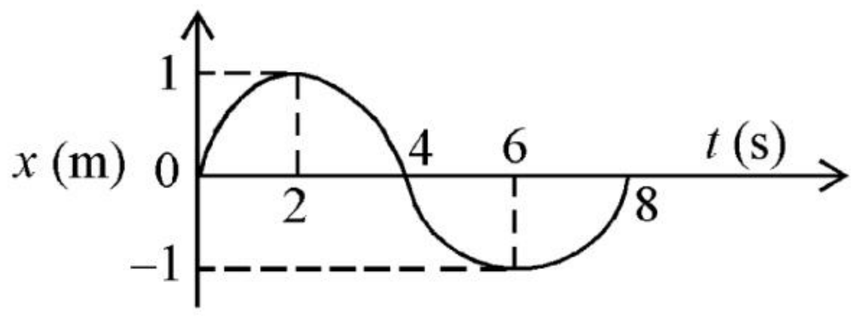

The $x$-$t$ graph of a particle performing simple harmonic motion is shown in the figure. The acceleration of the particle at $t = 2$ s is :

(1) $-\frac{\pi^2}{16}\ \text{m s}^{-2}$ (2) $\frac{\pi^2}{8}\ \text{m s}^{-2}$
(3) $-\frac{\pi^2}{8}\ \text{m s}^{-2}$ (4) $\frac{\pi^2}{16}\ \text{m s}^{-2}$



collegedunia.com
India's largest Student Review Platform

**Chemistry : Section-A (Q. No. 51 to 85)**

**51** The **right** option for the mass of $CO_2$ produced by heating 20 g of 20% pure limestone is (Atomic mass of Ca = 40)

$$\left[CaCO_3 \xrightarrow{1200\ K} CaO + CO_2\right]$$

(1) 1.32 g (2) 1.12 g
(3) 1.76 g (4) 2.64 g

**52** Some tranquilizers are listed below. Which one from the following belongs to barbiturates?
(1) Veronal
(2) Chlordiazepoxide
(3) Meprobamate
(4) Valium

**53** Given below are two statements : one is labelled as **Assertion A** and the other is labelled as **Reason R** :
**Assertion A :** Helium is used to dilute oxygen in diving apparatus.
**Reasons R :** Helium has high solubility in $O_2$.
In the light of the above statements, choose the **correct** answer from the options given below :
(1) **A** is false but **R** is true.
(2) Both **A** and **R** are true and **R** is the correct explanation of **A**.
(3) Both **A** and **R** are true and **R** is **NOT** the correct explanation of **A**.
(4) **A** is true but **R** is false.

**54** Given below are two statements : one is labelled as **Assertion A** and the other is labelled as **Reason R** :
**Assertion A :** Metallic sodium dissolves in liquid ammonia giving a deep blue solution, which is paramagnetic.
**Reasons R :** The deep blue solution is due to the formation of amide.
In the light of the above statements, choose the **correct** answer from the options given below :
(1) **A** is false but **R** is true.
(2) Both **A** and **R** are true and **R** is the correct explanation of **A**.
(3) Both **A** and **R** are true but **R** is **NOT** the correct explanation of **A**.
(4) **A** is true but **R** is false.

**55** The **correct** order of energies of molecular orbitals of $N_2$ molecule, is :

(1) $\sigma 1s < \sigma^* 1s < \sigma 2s < \sigma^* 2s < \left(\pi 2p_x = \pi 2p_y\right) < \left(\pi^* 2p_x = \pi^* 2p_y\right) < \sigma 2p_z < \sigma^* 2p_z$

(2) $\sigma 1s < \sigma^* 1s < \sigma 2s < \sigma^* 2s < \left(\pi 2p_x = \pi 2p_y\right) < \sigma 2p_z < \left(\pi^* 2p_x = \pi^* 2p_y\right) < \sigma^* 2p_z$

(3) $\sigma 1s < \sigma^* 1s < \sigma 2s < \sigma^* 2s < \sigma 2p_z < \left(\pi 2p_x = \pi 2p_y\right) < \left(\pi^* 2p_x = \pi^* 2p_y\right) < \sigma^* 2p_z$

(4) $\sigma 1s < \sigma^* 1s < \sigma 2s < \sigma^* 2s < \sigma 2p_z < \sigma^* 2p_z < \left(\pi 2p_x = \pi 2p_y\right) < \left(\pi^* 2p_x = \pi^* 2p_y\right)$

**56** Given below are two statements : one is labelled as **Assertion A** and the other is labelled as **Reason R** :
**Assertion A :** A reaction can have zero activation energy.
**Reasons R :** The minimum extra amount of energy absorbed by reactant molecules so that their energy becomes equal to threshold value, is called activation energy.
In the light of the above statements, choose the **correct** answer from the options given below :
(1) **A** is false but **R** is true.
(2) Both **A** and **R** are true and **R** is the correct explanation of **A**.
(3) Both **A** and **R** are true and **R** is **NOT** the correct explanation of **A**.
(4) **A** is true but **R** is false.

**57** Weight (g) of two moles of the organic compound, which is obtained by heating sodium ethanoate with sodium hydroxide in presence of calcium oxide is :
(1) 18 (2) 16
(3) 32 (4) 30



collegedunia.com
India's largest Student Review Platform

**58**

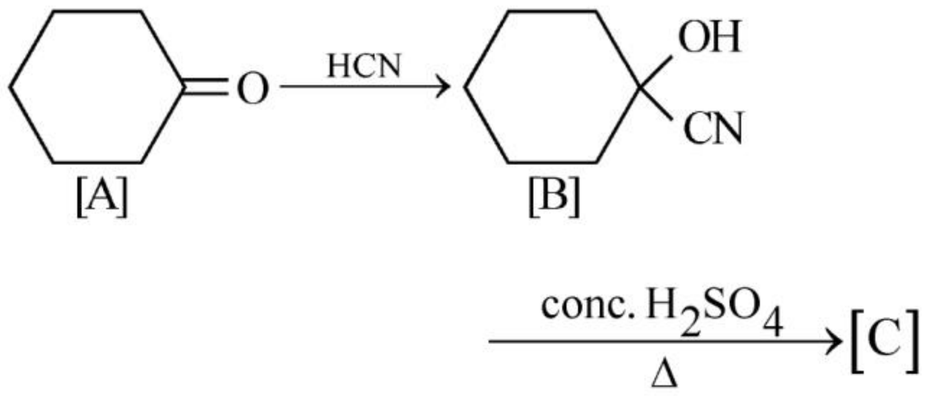

Complete the following reaction :

[C] is _____.

(1) 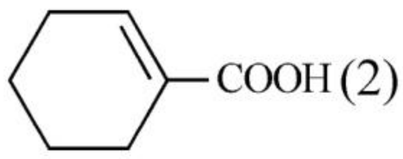

(2) 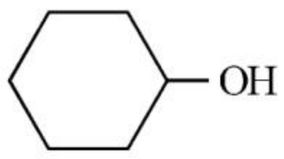


(3) 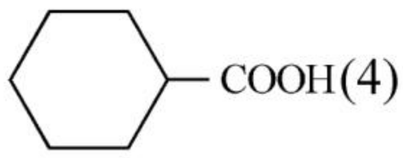

(4) 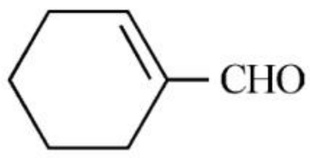


**59** Select the **correct** statements from the following :

A. Atoms of all elements are composed of two fundamental particles.

B. The mass of the electron is $9.10939 \times 10^{-31}$ kg.

C. All the isotopes of a given element show same chemical properties.

D. Protons and electrons are collectively known as nucleons.

E. Dalton's atomic theory, regarded the atom as an ultimate particle of matter.

Choose the **correct** answer from the options given below :

(1) B, C and E only

(2) A, B and C only

(3) C, D and E only

(4) A and E only

**60** The stability of $Cu^{2+}$ is more than $Cu^{+}$ salts in aqueous solution due to -

(1) second ionisation enthalpy.

(2) first ionisation enthalpy.

(3) enthalpy of atomization.

(4) hydration energy.

**61** The relation between $n_m$, ($n_m$ = the number of permissible values of magnetic quantum number (m)) for a given value of azimuthal quantum number ($l$), is

(1) $n_m = l + 2$ (2) $l = \frac{n_m - 1}{2}$

(3) $l = 2n_m + 1$ (4) $n_m = 2l^2 + 1$

**62** Intermolecular forces are forces of attraction and repulsion between interacting particles that will include :

A. dipole - dipole forces.

B. dipole - induced dipole forces.

C. hydrogen bonding.

D. covalent bonding.

E. dispersion forces.

Choose the **most appropriate** answer from the options given below :

(1) A, C, D, E are correct.

(2) B, C, D, E are correct.

(3) A, B, C, D are correct.

(4) A, B, C, E are correct.

**63** Homoleptic complex from the following complexes is :

(1) Triamminetriaquachromium (III) chloride

(2) Potassium trioxalatoaluminate (III)

(3) Diamminechloridonitrito - N - platinum (II)

(4) Pentaamminecarbonatocobalt (III) chloride



collegedunia.com
India's largest Student Review Platform

**64** Which of the following reactions will NOT give primary amine as the product?

(1) $CH_3CONH_2 \xrightarrow[\text{(ii) } H_3O\oplus]{\text{(i) } LiAlH_4}$ Product

(2) $CH_3\ CONH_2 \xrightarrow{Br_2\ /\ KOH}$ Product

(3) $CH_3CN \xrightarrow[\text{(ii) } H_3O\oplus]{\text{(i) } LiAlH_4}$ Product

(4) $CH_3NC \xrightarrow[\text{(ii) } H_3O\oplus]{\text{(i) } LiAlH_4}$ Product

**65** Which one of the following statements is **correct**?

(1) Mg plays roles in neuromuscular function and interneuronal transmission.

(2) The daily requirement of Mg and Ca in the human body is estimated to be 0.2 - 0.3 g.

(3) All enzymes that utilise ATP in phosphate transfer require Ca as the cofactor.

(4) The bone in human body is an inert and unchanging substance.

**66** Amongst the given options which of the following molecules / ion acts as a Lewis acid?

(1) $OH^-$ (2) $NH_3$

(3) $H_2O$ (4) $BF_3$

**67** Which amongst the following options is **correct** graphical representation of Boyle's Law?

(1)
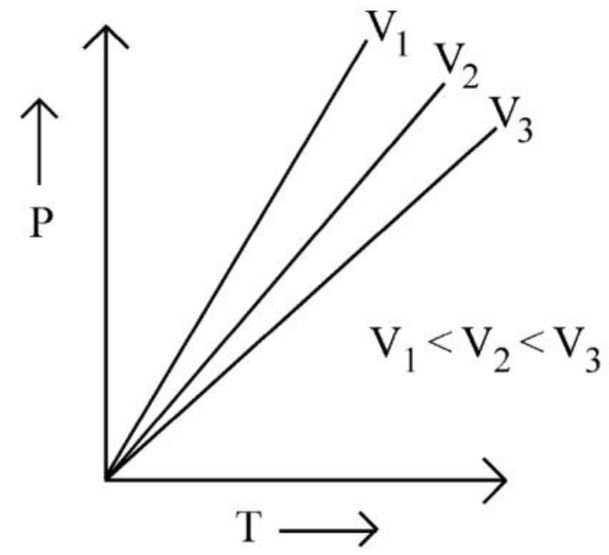


(2)
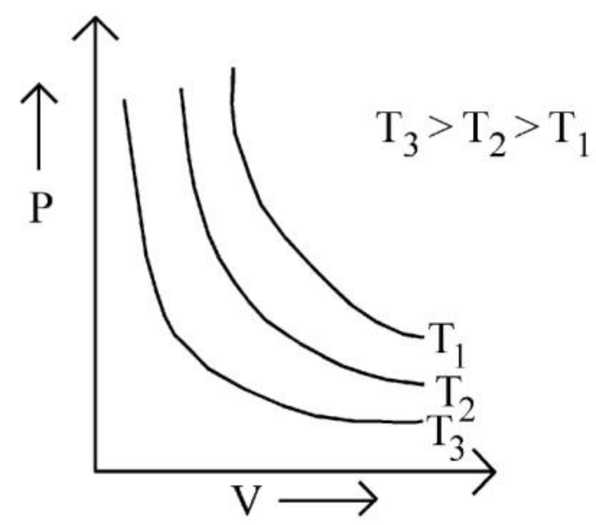


(3)
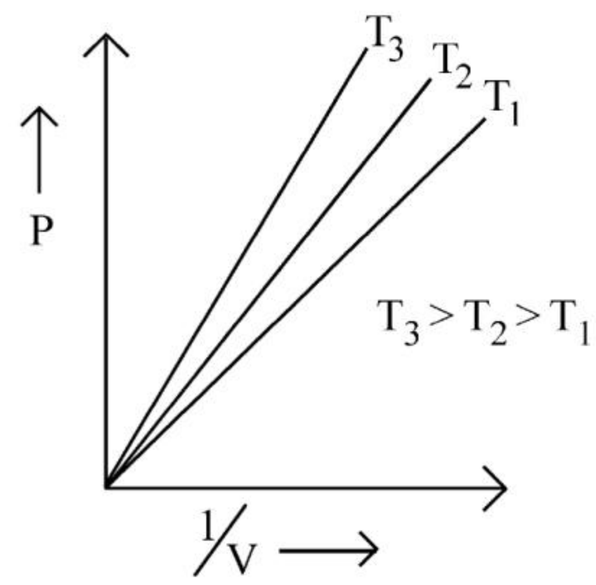


(4)
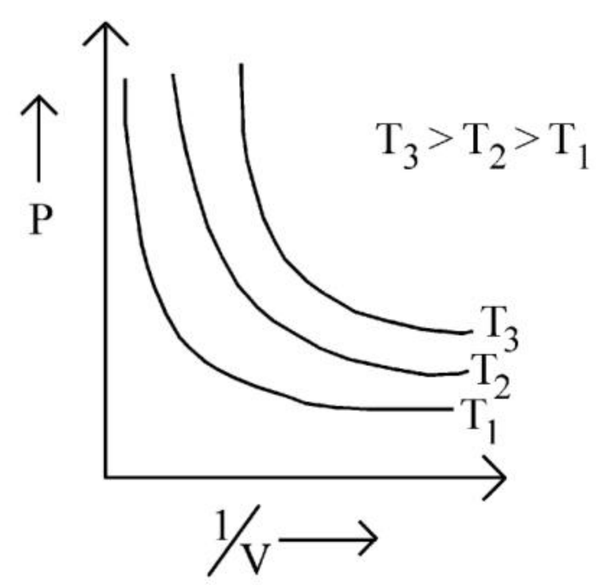




collegedunia
India's largest Student Review Platform

**68** Match **List - I** with **List - II** :

| | **List - I** | | **List - II** |
|---|---|---|---|
| A. | Coke | I. | Carbon atoms are $sp^3$ hybridised. |
| B. | Diamond | II. | Used as a dry lubricant |
| C. | Fullerene | III. | Used as a reducing agent |
| D. | Graphite | IV. | Cage like molecules |

Choose the **correct** answer from the options given below :

(1) A-III, B-IV, C-I, D-II

(2) A-II, B-IV, C-I, D-III

(3) A-IV, B-I, C-II, D-III

(4) A-III, B-I, C-IV, D-II

**69** The element expected to form largest ion to achieve the nearest noble gas configuration is :

(1) Na (2) O

(3) F (4) N

**70** Given below are two statements :

**Statement I :** A unit formed by the attachment of a base to 1' position of sugar is known as nucleoside

**Statement II :** When nucleoside is linked to phosphorous acid at 5'-position of sugar moiety, we get nucleotide.

In the light of the above statements, choose the **correct** answer from the options given below :

(1) Statement **I** is false but Statement **II** is true.

(2) Both Statement **I** and Statement **II** are true.

(3) Both Statement **I** and Statement **II** are false.

(4) Statement **I** is true but Statement **II** is false.

**71** Which one is an example of heterogenous catalysis?

(1) Combination between dinitrogen and dihydrogen to form ammonia in the presence of finely divided iron.

(2) Oxidation of sulphur dioxide into sulphur trioxide in the presence of oxides of nitrogen.

(3) Hydrolysis of sugar catalysed by $H^+$ ions.

(4) Decomposition of ozone in presence of nitrogen monoxide.

**72**

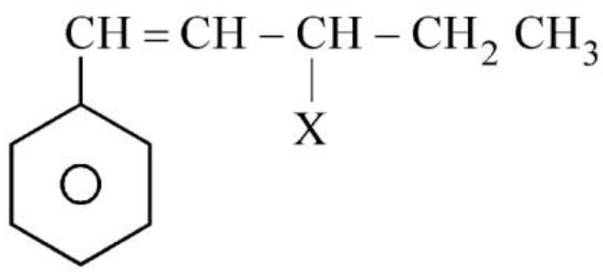

The given compound

is an example of _____.

(1) vinylic halide

(2) benzylic halide

(3) aryl halide

(4) allylic halide

**73** In Lassaigne's extract of an organic compound, both nitrogen and sulphur are present, which gives blood red colour with $Fe^{3+}$ due to the formation of -

(1) $\left[Fe(SCN)\right]^{2+}$

(2) $Fe_4\left[Fe(CN)_6\right]_3 \cdot xH_2O$

(3) NaSCN

(4) $\left[Fe(CN)_5NOS\right]^{4-}$



collegedunia.com
India's largest Student Review Platform

**74** Which amongst the following molecules on polymerization produces neoprene?

(1) $H_2C = \overset{\overset{\displaystyle CH_3}{|}}{C} - CH = CH_2$

(2) $H_2C = CH - CH = CH_2$

(3) $H_2C = \overset{\overset{\displaystyle Cl}{|}}{C} - CH = CH_2$

(4) $H_2C = CH - C \equiv CH$

**75** Given below are two statements : one is labelled as **Assertion A** and the other is labelled as **Reason R** :

**Assertion A :** In equation $\Delta_r G = -nFE_{cell}$, value of $\Delta_r G$ depends on n.

**Reasons R :** $E_{cell}$ is an intensive property and $\Delta_r G$ is an extensive property.

In the light of the above statements, choose the **correct** answer from the options given below :

(1) **A** is false but **R** is true.

(2) Both **A** and **R** are true and **R** is the correct explanation of **A**.

(3) Both **A** and **R** are true and **R** is **NOT** the correct explanation of **A**.

(4) **A** is true but **R** is false.

**76** A compound is formed by two elements A and B. The element B forms cubic close packed structure and atoms of A occupy 1/3 of tetrahedral voids. If the formula of the compound is $A_xB_y$, then the value of $x + y$ is in option

(1) 2 (2) 5

(3) 4 (4) 3

**77** Amongst the following, the total number of species NOT having eight electrons around central atom in its outer most shell, is

$NH_3, AlCl_3, BeCl_2, CCl_4, PCl_5$ :

(1) 1 (2) 3

(3) 2 (4) 4

**78** Which of the following statements are **NOT** correct?

A. Hydrogen is used to reduce heavy metal oxides to metals.

B. Heavy water is used to study reaction mechanism.

C. Hydrogen is used to make saturated fats from oils.

D. The H-H bond dissociation enthalpy is lowest as compared to a single bond between two atoms of any element.

E. Hydrogen reduces oxides of metals that are more active than iron.

Choose the **most appropriate** answer from the options given below :

(1) A, B, C only (2) B, C, D, E only

(3) B, D only (4) D, E only

**79**

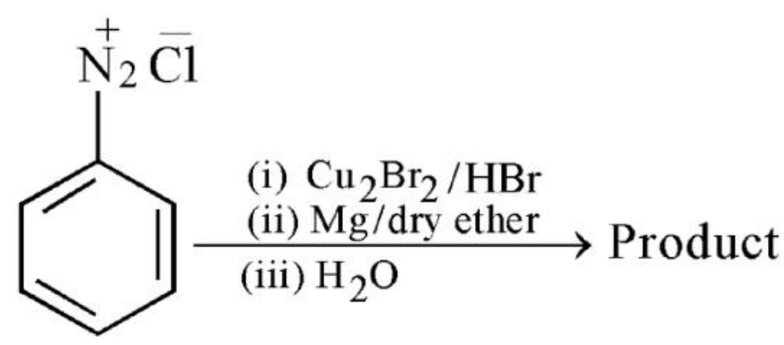

Identify the product in the following reaction:

(1) 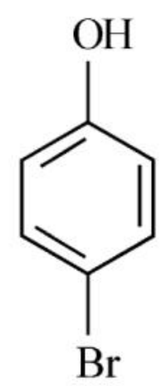


(2) 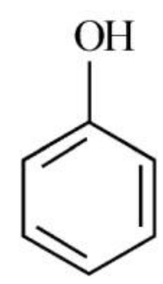


(3) 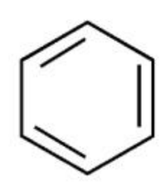

(4) 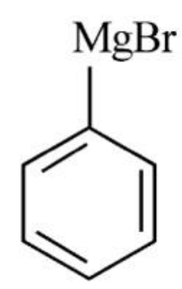




collegedunia
India's largest Student Review Platform

**80** The conductivity of centimolar solution of KCl at 25°C is 0.0210 $ohm^{-1}$ $cm^{-1}$ and the resistance of the cell containing the solution at 25°C is 60 ohm. The value of cell constant is -

(1) 3.34 $cm^{-1}$ (2) 1.34 $cm^{-1}$
(3) 3.28 $cm^{-1}$ (4) 1.26 $cm^{-1}$

**81** The number of $\sigma$ bonds, $\pi$ bonds and lone pair of electrons in pyridine, respectively are:

(1) 12, 2, 1 (2) 11, 2, 0
(3) 12, 3, 0 (4) 11, 3, 1

**82** Taking stability as the factor, which one of the following represents **correct** relationship?

(1) $TlI > TlI_3$ (2) $TlCl_3 > TlCl$
(3) $InI_3 > InI$ (4) $AlCl > AlCl_3$

**83**

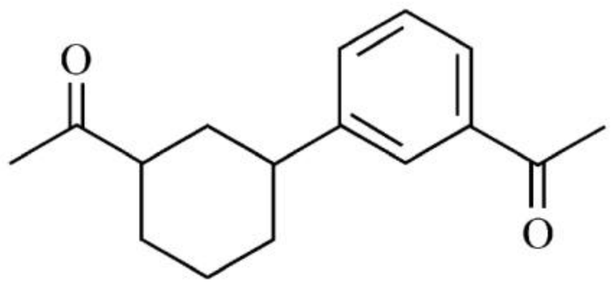

Identify product (A) in the following reaction:

$$\xrightarrow[\text{conc. HCl}]{\text{Zn–Hg}} (A) + 2H_2O$$

(1) 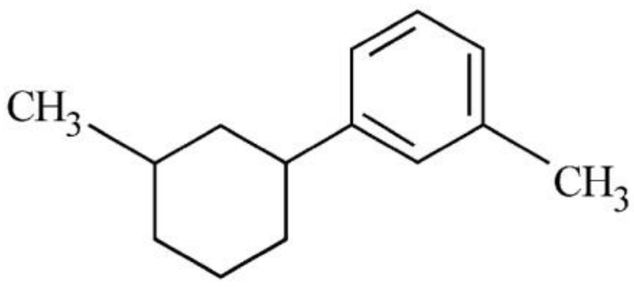

(2) 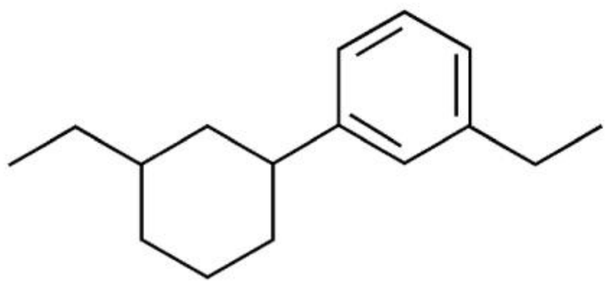

(3) 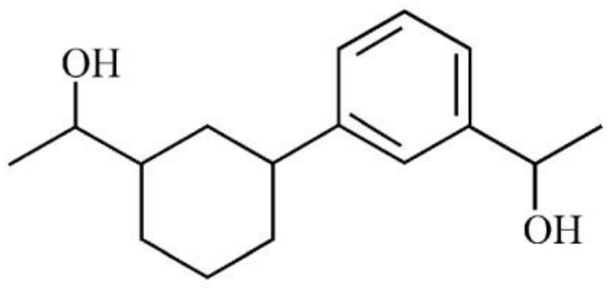

(4) 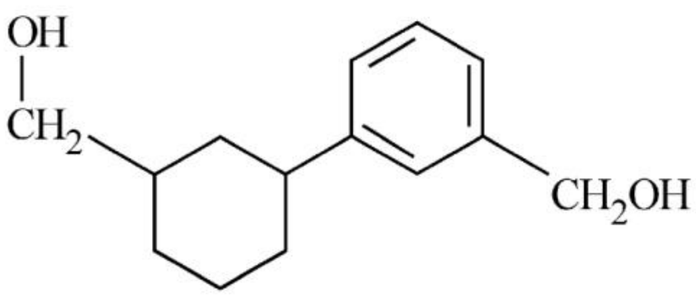

**84** For a certain reaction, the rate = $k[A]^2[B]$, when the initial concentration of A is tripled keeping concentration of B constant, the initial rate would

(1) increase by a factor of three.

(2) decrease by a factor of nine.

(3) increase by a factor of six.

(4) increase by a factor of nine.

**85**

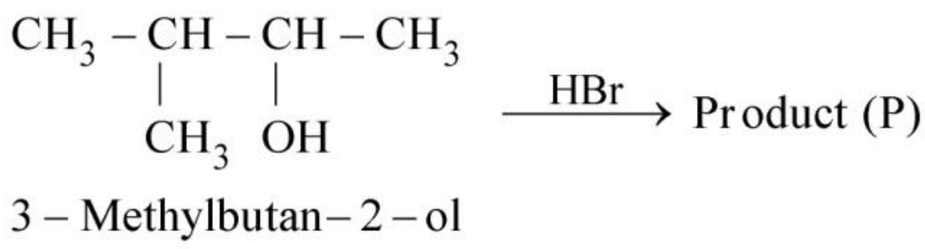

Consider the following reaction and identify the product (P).

3 – Methylbutan – 2 – ol

(1) 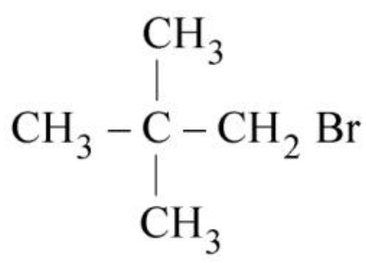

(2) 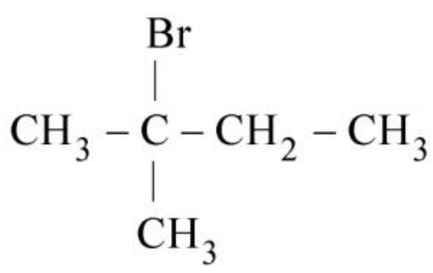

(3) $CH_3CH = CH - CH_3$

(4) 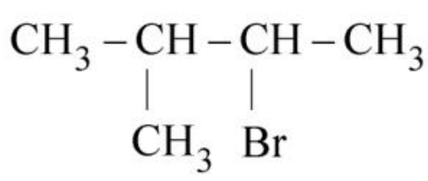



collegedunia.com
India's largest Student Review Platform

**Chemistry : Section-B (Q. No. 86 to 100)**

**86** Which amongst the following options is the **correct** relation between change in enthalpy and change in internal energy?

(1) $\Delta H + \Delta U = \Delta nR$

(2) $\Delta H = \Delta U - \Delta n_g RT$

(3) $\Delta H = \Delta U + \Delta n_g RT$

(4) $\Delta H - \Delta U = -\Delta nRT$

**87** The equilibrium concentrations of the species in the reaction $A + B \rightleftharpoons C + D$ are 2, 3, 10 and 6 mol $L^{-1}$, respectively at 300 K. $\Delta G°$ for the reaction is (R = 2 cal / mol K)

(1) – 13.73 cal (2) 1372.60 cal

(3) – 137.26 cal (4) – 1381.80 cal

**88**

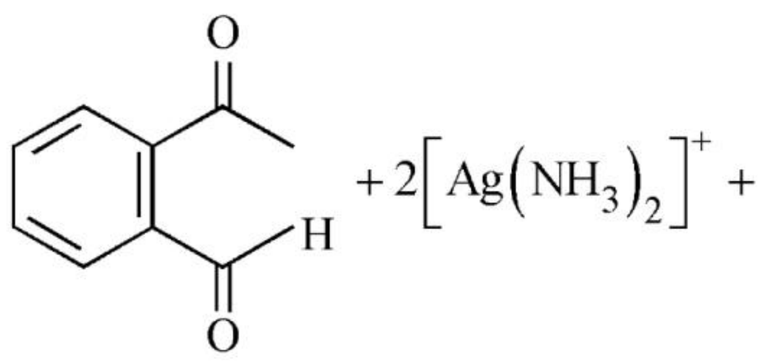

Identify the major product obtained in the following reaction :

$3\ ^-OH \xrightarrow{\Delta}$ major product

(1) 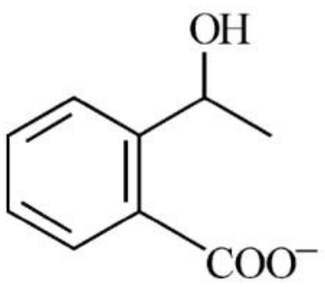


(2) 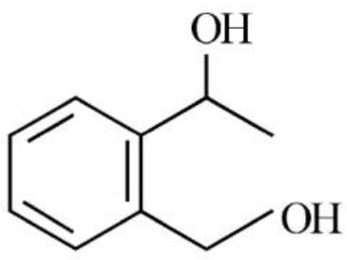


(3) 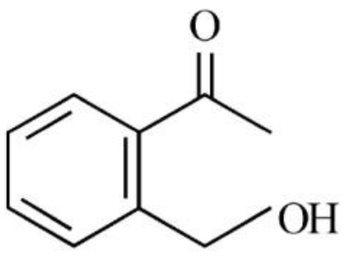


(4) 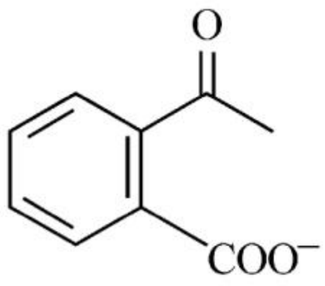


**89** Pumice stone is an example of -

(1) foam (2) sol

(3) gel (4) solid sol

**90** On balancing the given redox reaction,

$$a\ Cr_2O_7^{2-} + b\ SO_3^{2-}(aq) + c\ H^+(aq) \rightarrow$$

$$2a\ Cr^{3+}(aq) + b\ SO_4^{2-}(aq) + \frac{c}{2} H_2O(\ell)$$

the coefficients a, b and c are found to be, respectively -

(1) 8, 1, 3 (2) 1, 3, 8

(3) 3, 8, 1 (4) 1, 8, 3

**91** What fraction of one edge centred octahedral void lies in one unit cell of fcc?

(1) $\frac{1}{12}$ (2) $\frac{1}{2}$

(3) $\frac{1}{3}$ (4) $\frac{1}{4}$

**92** Given below are two statements :

**Statement I :** The nutrient deficient water bodies lead to eutrophication.

**Statement II :** Eutrophication leads to decrease in the level of oxygen in the water bodies.

In the light of the above statements, choose the **correct** answer from the options given below :

(1) **Statement I** is incorrect but **Statement II** is true.

(2) Both **Statement I** and **Statement II** are true.

(3) Both **Statement I** and **Statement II** are false.

(4) **Statement I** is correct but **Statement II** is false.



collegedunia.com
India's largest Student Review Platform

**93** Which amongst the following will be most readily dehydrated under acidic conditions ?

(1) 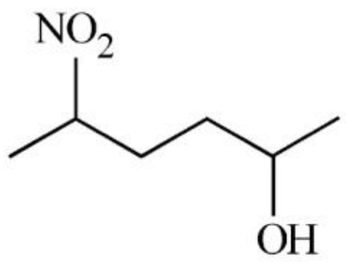

(2) 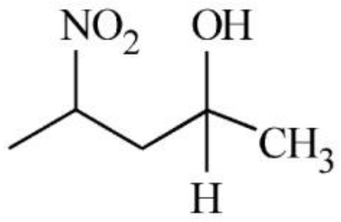

(3) 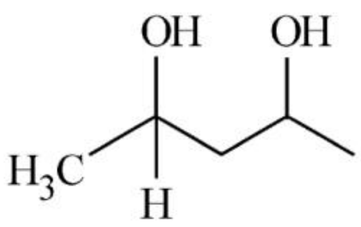

(4) 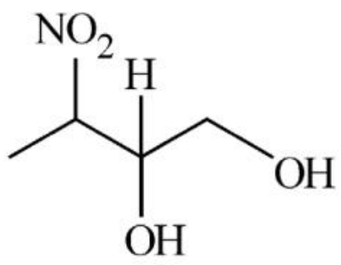

**94** Match **List - I** with **List - II** :

| **List - I (Oxoacids of Sulphur)** | **List - II (Bonds)** |
|---|---|
| A. Peroxodisulphuric acid | I. Two S-OH, Four S=O, One S-O-S |
| B. Sulphuric acid | II. Two S-OH, One S=O |
| C. Pyrosulphuric acid | III. Two S-OH, Four S=O, One S-O-O-S |
| D. Sulphurous acid | IV. Two S-OH, Two S=O |

Choose the **correct** answer from the options given below :

(1) A-III, B-IV, C-II, D-I

(2) A-I, B-III, C-II, D-IV

(3) A-III, B-IV, C-I, D-II

(4) A-I, B-III, C-IV, D-II

**95** Identify the final product [D] obtained in the following sequence of reactions.

$$CH_3CHO \xrightarrow[\text{ii) } H_3O^+]{\text{i) } LiAlH_4} [A] \xrightarrow[\Delta]{H_2SO_4} [B]$$

$$\xrightarrow{HBr} [C] \xrightarrow[\text{Na/dry ether}]{\text{Br-C}_6\text{H}_4} [D]$$

(1) $HC \equiv C^{\ominus} Na^+$

(2) 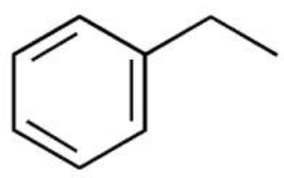

(3) 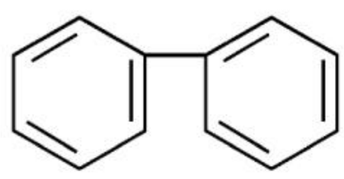

(4) $C_4H_{10}$

**96** Which complex compound is most stable?

(1) $\left[Co(NH_3)_6\right]_2(SO_4)_3$

(2) $\left[Co(NH_3)_4(H_2O)Br\right](NO_3)_2$

(3) $\left[Co(NH_3)_3(NO_3)_3\right]$

(4) $\left[CoCl_2(en)_2\right]NO_3$



collegedunia.com
India's largest Student Review Platform

**97**

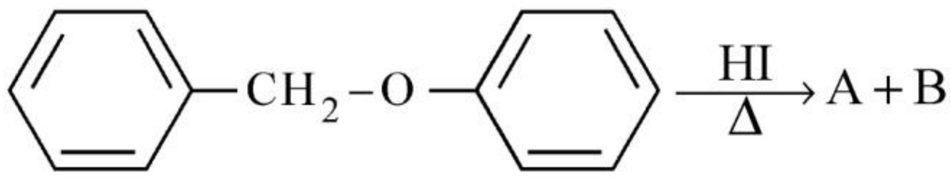

Consider the following reaction :

Identify products A and B.

(1) A = 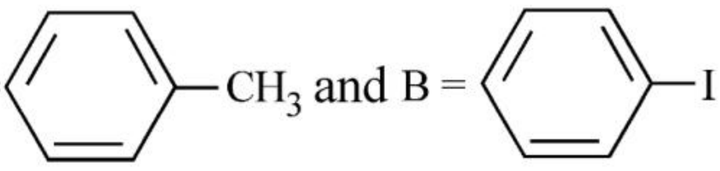 $CH_3$ and B = 

(2) A = 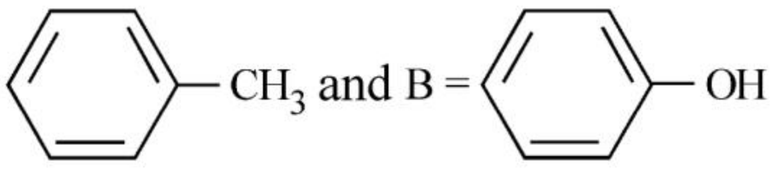 $CH_3$ and B = 

(3) A = 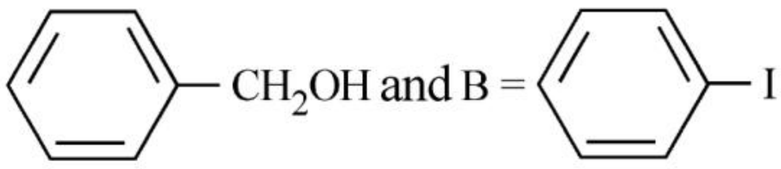 $CH_2OH$ and B = 

(4) A = 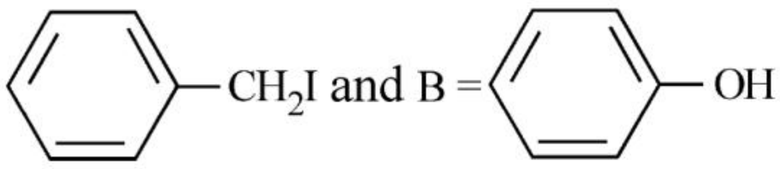 $CH_2I$ and B = 

**98** Which of the following statements are **INCORRECT**?

A. All the transition metals except scandium form MO oxides which are ionic.

B. The highest oxidation number corresponding to the group number in transition metal oxides is attained in $Sc_2O_3$ to $Mn_2O_7$.

C. Basic character increases from $V_2O_3$ to $V_2O_4$ to $V_2O_5$.

D. $V_2O_4$ dissolves in acids to give $VO_4^{3-}$ salts.

E. CrO is basic but $Cr_2O_3$ is amphoteric.

Choose the **correct** answer from the options given below :

(1) B and C only

(2) A and E only

(3) B and D only

(4) C and D only

**99** Consider the following compounds/species:

i. 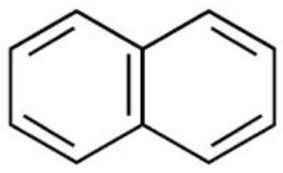

ii. 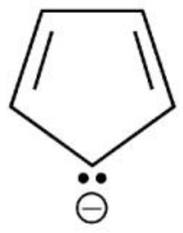

iii. 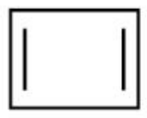

iv. 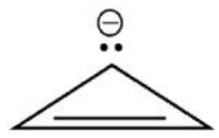

v. 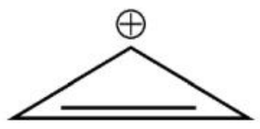

vi. 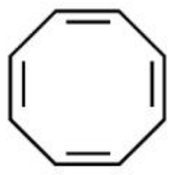

vii. 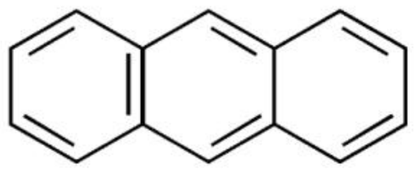

The number of compounds/species which obey Huckel's rule is _____.

(1) 5 (2) 4

(3) 6 (4) 2

**100** The reaction that does **NOT** take place in a blast furnace between 900 K to 1500 K temperature range during extraction of iron is :

(1) $CaO + SiO_2 \rightarrow CaSiO_3$

(2) $Fe_2O_3 + CO \rightarrow 2FeO + CO_2$

(3) $FeO + CO \rightarrow Fe + CO_2$

(4) $C + CO_2 \rightarrow 2CO$



collegedunia.com
India's largest Student Review Platform

**Botany : Section-A (Q. No. 101 to 135)**

**101** Which micronutrient is required for splitting of water molecule during photosynthesis?
(1) copper (2) manganese
(3) molybdenum (4) magnesium

**102** Unequivocal proof that DNA is the genetic material was first proposed by
(1) Wilkins and Franklin
(2) Frederick Griffith
(3) Alfred Hershey and Martha Chase
(4) Avery, Macleoid and McCarthy

**103** Given below are two statements :
**Statement I** : Endarch and exarch are the terms often used for describing the position of secondary xylem in the plant body.
**Statement II** : Exarch condition is the most common feature of the root system.
In the light of the above statements, choose the **correct** answer from the options given below :
(1) **Statement I** is incorrect but **Statement II** is true.
(2) Both **Statement I** and **Statement II** are true.
(3) Both **Statement I** and **Statement II** are false.
(4) **Statement I** is correct but **Statement II** is false.

**104** Cellulose does not form blue colour with Iodine because
(1) It breakes down when iodine reacts with it.
(2) It is a disaccharide.
(3) It is a helical molecule.
(4) It does not contain complex helices and hence cannot hold iodine molecules.

**105** Family Fabaceae differs from Solanaceae and Liliaceae. With respect to the stamens, pick out the characteristics specific to family Fabaceae but not found in Solanaceae or Liliaceae.
(1) Epiphyllous and Dithecous anthers
(2) Diadelphous and Dithecous anthers
(3) Polyadelphous and epipetalous stamens
(4) Monoadelphous and Monothecous anthers

**106** The reaction centre in PS II has an absorption maxima at
(1) 780 nm (2) 680 nm
(3) 700 nm (4) 660 nm

**107** Upon exposure to UV radiation, DNA stained with ethidium bromide will show
(1) Bright orange colour
(2) Bright red colour
(3) Bright blue colour
(4) Bright yellow colour

**108** The phenomenon of pleiotropism refers to
(1) more than two genes affecting a single character.
(2) presence of several alleles of a single gene controlling a single crossover.
(3) presence of two alleles, each of the two genes controlling a single trait.
(4) a single gene affecting multiple phenotypic expression.

**109** The historic Convention on Biological Diversity, 'The Earth Summit' was held in Rio de Janeiro in the year :
(1) 2002 (2) 1985
(3) 1992 (4) 1986

**110** During the purification process for recombinant DNA technology, addition of chilled ethanol precipitates out
(1) Polysaccharides (2) RNA
(3) DNA (4) Histones

**111** Frequency of recombination between gene pairs on same chromosome as a measure of the distance between genes to map their position on chromosome, was used for the first time by
(1) Henking
(2) Thomas Hunt Morgan
(3) Sutton and Boveri
(4) Alfred Sturtevant



collegedunia.com
India's largest Student Review Platform

**112** Given below are two statements : One is labelled as **Assertion A** and the other is labelled as **Reason R** :

**Assertion A** : The first stage of gametophyte in the life cycle of moss is protonema stage.

**Reason R** : Protonema develops directly from spores produced in capsule.

In the light of the above statements, choose the **most appropriate** answer from the options given below :

(1) **A** is not correct but **R** is correct.
(2) Both **A** and **R** are correct and **R** is the correct explanation of **A**.
(3) Both **A** and **R** are correct but **R** is NOT the correct explanation of **A**.
(4) **A** is correct but **R** is not correct.

**113** Among eukaryotes, replication of DNA takes place in -

(1) $G_2$ phase (2) M phase
(3) S phase (4) $G_1$ phase

**114** What is the function of tassels in the corn cob?

(1) To protect seeds
(2) To attract insects
(3) To trap pollen grains
(4) To disperse pollen grains

**115** In the equation

$$\boxed{GPP - R = NPP}$$

GPP is Gross Primary Productivity
NPP is Net Primary Productivity
R here is _____.

(1) Reproductive allocation
(2) Photosynthetically active radiation
(3) Respiratory quotient
(4) Respiratory loss

**116** Which hormone promotes internode/petiole elongation in deep water rice?

(1) 2, 4-D (2) $GA_3$
(3) Kinetin (4) Ethylene

**117** Axile placentation is observed in

(1) China rose, Petunia and Lemon
(2) Mustard, Cucumber and Primrose
(3) China rose, Beans and Lupin
(4) Tomato, Dianthus and Pea

**118** The process of appearance of recombination nodules occurs at which sub stage of prophase I in meiosis?

(1) Diakinesis (2) Zygotene
(3) Pachytene (4) Diplotene

**119** The thickness of ozone in a column of air in the atmosphere is measured in terms of :

(1) Kilobase (2) Dobson units
(3) Decibels (4) Decameter

**120** Given below are two statements :

**Statement I** : The forces generated by transpiration can lift a xylem-sized column of water over 130 meters height.

**Statement II** : Transpiration cools leaf surfaces sometimes 10 to 15 degrees, by evaporative cooling.

In the light of the above statements, choose the **most appropriate** answer from the options given below :

(1) **Statement I** is incorrect but **Statement II** is correct.
(2) Both **Statement I** and **Statement II** are correct.
(3) Both **Statement I** and **Statement II** are incorrect.
(4) **Statement I** is correct but **Statement II** is incorrect.

**121** Which of the following stages of meiosis involves division of centromere?

(1) Telophase (2) Metaphase I
(3) Metaphase II (4) Anaphase II



collegedunia.com
India's largest Student Review Platform

**122** Identify the **correct** statements :

A. Detrivores perform fragmentation.

B. The humus is further degraded by some microbes during mineralization.

C. Water soluble inorganic nutrients go down into the soil and get precipitated by a process called leaching.

D. The detritus food chain begins with living organisms.

E. Earthworms break down detritus into smaller particles by a process called catabolism.

Choose the **correct** answer from the options given below :

(1) D, E, A only (2) A, B, C only

(3) B, C, D only (4) C, D, E only

**123** In angiosperm, the haploid, diploid and triploid structures of a fertilized embryo sac sequentially are :

(1) Synergids, antipodals and Polar nuclei

(2) Synergids, Primary endosperm nucleus and zygote

(3) Antipodals, synergids, and primary endosperm nucleus

(4) Synergids, Zygote and Primary endosperm nucleus

**124** Among 'The Evil Quartet', which one is considered the most important cause driving extinction of species?

(1) Co-extinctions

(2) Habitat loss and fragmentation

(3) Over exploitation for economic gain

(4) Alien species invasions

**125** In tissue culture experiments, leaf mesophyll cells are put in a culture medium to form callus. This phenomenon may be called as :

(1) Senescence

(2) Differentiation

(3) Dedifferentiation

(4) Development

**126** In gene gun method used to introduce alien DNA into host cells, microparticles of _____ metal are used.

(1) Silver

(2) Copper

(3) Zinc

(4) Tungsten or gold

**127** Large, colourful, fragrant flowers with nectar are seen in :

(1) wind pollinated plants

(2) insect pollinated plants

(3) bird pollinated plants

(4) bat pollinated plants

**128** Expressed Sequence Tags (ESTs) refers to

(1) Certain important expressed genes.

(2) All genes that are expressed as RNA.

(3) All genes that are expressed as proteins.

(4) All genes whether expressed or unexpressed.

**129** Movement and accumulation of ions across a membrane against their concentration gradient can be explained by

(1) Active Transport

(2) Osmosis

(3) Facilitated Diffusion

(4) Passive Transport

**130** Given below are two statements : One is labelled as **Assertion A** and the other is labelled as **Reason R** :

**Assertion A** : ATP is used at two steps in glycolysis.

**Reason R** : First ATP is used in converting glucose into glucose-6-phosphate and second ATP is used in conversion of fructose-6-phosphate into fructose-1-6-diphosphate.

In the light of the above statements, choose the **correct** answer from the options given below :

(1) **A** is false but **R** is true.

(2) Both **A** and **R** are true and **R** is the correct explanation of **A**.

(3) Both **A** and **R** are true but **R** is NOT the correct explanation of **A**.

(4) **A** is true but **R** is false.



collegedunia.com
India's largest Student Review Platform

**131** Spraying of which of the following phytohormone on juvenile conifers helps in hastening the maturity period, that leads to early seed production?
(1) Abscisic Acid
(2) Indole-3-butyric Acid
(3) Gibberellic Acid
(4) Zeatin

**132** Identify the pair of heterosporous pteridophytes among the following :
(1) *Equisetum* and *Salvinia*
(2) *Lycopodium* and *Selaginella*
(3) *Selaginella* and *Salvinia*
(4) *Psilotum* and *Salvinia*

**133** Given below are two statements : One is labelled as **Assertion A** and the other is labelled as **Reason R** :
**Assertion A** : Late wood has fewer xylary elements with narrow vessels.
**Reason R** : Cambium is less active in winters.
In the light of the above statements, choose the **correct** answer from the options given below :
(1) **A** is false but **R** is true.
(2) Both **A** and **R** are true and R is the correct explanation of **A**.
(3) Both **A** and **R** are true but **R** is NOT the correct explanation of **A**.
(4) **A** is true but **R** is false.

**134** What is the role of RNA polymerase III in the process of transcription in Eukaryotes?
(1) Transcription of only snRNAs
(2) Transcription of rRNAs (28S, 18S and 5.8S)
(3) Transcription of tRNA, 5 srRNA and snRNA
(4) Transcription of precursor of mRNA

**135** How many ATP and $NADPH_2$ are required for the synthesis of one molecule of Glucose during Calvin cycle?
(1) 18 ATP and 16 $NADPH_2$
(2) 12 ATP and 12 $NADPH_2$
(3) 18 ATP and 12 $NADPH_2$
(4) 12 ATP and 16 $NADPH_2$

**Botany : Section-B (Q. No. 136 to 150)**

**136** Match **List I** with **List II** :

| **List I** | **List II** |
|---|---|
| A. Iron | I. Synthesis of auxin |
| B. Zinc | II. Component of nitrate reductase |
| C. Boron | III. Activator of catalase |
| D. Molybdenum | IV. Cell elongation and differentiation |

Choose the correct answer from the options given below :
(1) A-II, B-IV, C-I, D-III
(2) A-III, B-II, C-I, D-IV
(3) A-II, B-III, C-IV, D-I
(4) A-III, B-I, C-IV, D-II

**137** How many different proteins does the ribosome consist of?
(1) 20 (2) 80
(3) 60 (4) 40

**138** Match **List I** with **List II** :

| **List I** | **List II** |
|---|---|
| A. Oxidative decarboxylation | I. Citrate synthase |
| B. Glycolysis | II. Pyruvate dehydrogenase |
| C. Oxidative phosphorylation | III. Electron transport system |
| D. Tricarboxylic acid cycle | IV. EMP pathway |

Choose the correct answer from the options given below :
(1) A-II, B-IV, C-III, D-I
(2) A-III, B-IV, C-II, D-I
(3) A-II, B-IV, C-I, D-III
(4) A-III, B-I, C-II, D-IV



collegedunia.com
India's largest Student Review Platform

**139** Match **List I** with **List II** :

| **List I (Interaction)** | **List II (Species A and B)** |
|---|---|
| A. Mutualism | I. +(A), O(B) |
| B. Commensalism | II. –(A), O(B) |
| C. Amensalism | III. +(A), –(B) |
| D. Parasitism | IV. +(A), +(B) |

Choose the **correct** answer from the options given below :

(1) A-III, B-I, C-IV, D-II
(2) A-IV, B-II, C-I, D-III
(3) A-IV, B-I, C-II, D-III
(4) A-IV, B-III, C-I, D-II

**140** Given below are two statements :

**Statement I** : Gause's 'Competitive Exclusion Principle' states that two closely related species competing for the same resources cannot co-exist indefinitely and competitively inferior one will be eliminated eventually.

**Statement II** : In general, carnivores are more adversely affected by competition than herbivores.

In the light of the above statements, choose the **correct** answer from the options given below :

(1) **Statement I** is incorrect but **Statement II** is true.
(2) Both **Statement I** and **Statement II** are true.
(3) Both **Statement I** and **Statement II** are false.
(4) **Statement I** is correct but **Statement II** is false.

**141** Identify the **correct** statements :

A. Lenticels are the lens-shaped openings permitting the exchange of gases.
B. Bark formed early in the season is called hard bark.
C. Bark is a technical term that refers to all tissues exterior to vascular cambium.
D. Bark refers to periderm and secondary phloem.
E. Phellogen is single-layered in thickness.

Choose the correct answer from the options given below :

(1) B and C only (2) B, C and E only
(3) A and D only (4) A, B and D only

**142** Main steps in the formation of Recombinant DNA are given below. Arrange these steps in a correct sequence.

A. Insertion of recombinant DNA into the host cell.
B. Cutting of DNA at specific location by restriction enzyme.
C. Isolation of desired DNA fragment.
D. Amplification of gene of interest using PCR.

Choose the correct answer from the options given below :

(1) B, D, A, C (2) B, C, D, A
(3) C, A, B, D (4) C, B, D, A

**143** Given below are two statements : One is labelled as **Assertion A** and the other is labelled as **Reason R** :

**Assertion A** : In gymnosperms the pollen grains are released from the microsporangium and carried by air currents.

**Reason R** : Air currents carry the pollen grains to the mouth of the archegonia where the male gametes are discharged and pollen tube is not formed.

In the light of the above statements, choose the **correct** answer from the options given below :

(1) **A** is false but **R** is true.
(2) Both **A** and **R** are true and **R** is the correct explanation of **A**.
(3) Both **A** and **R** are true but **R** is NOT the correct explanation of **A**.
(4) **A** is true but **R** is false.

**144** Which one of the following statements is **NOT** correct?

(1) The amount of some toxic substances of industrial waste water increases in the organisms at successive trophic levels.
(2) The micro-organisms involved in biodegradation of organic matter in a sewage polluted water body consume a lot of oxygen causing the death of aquatic organisms.
(3) Algal blooms caused by excess of organic matter in water improve water quality and promote fisheries.
(4) Water hyacinth grows abundantly in eutrophic water bodies and leads to an imbalance in the ecosystem dynamics of the water body.



collegedunia.com
India's largest Student Review Platform

**145** Which of the following statements are correct about Klinefelter's Syndrome?

A. This disorder was first described by Langdon Down (1866).
B. Such an individual has overall masculine development. However, the feminine development is also expressed.
C. The affected individual is short statured.
D. Physical, psychomotor and mental development is retarded.
E. Such individuals are sterile.

Choose the **correct** answer from the options given below :

(1) A and E only (2) A and B only
(3) C and D only (4) B and E only

**146** Given below are two statements : One is labelled as **Assertion A** and the other is labelled as **Reason R** :

**Assertion A** : A flower is defined as modified shoot wherein the shoot apical meristem changes to floral meristem.

**Reason R** : Internode of the shoot gets condensed to produce different floral appendages laterally at successive nodes instead of leaves.

In the light of the above statements, choose the **correct** answer from the options given below :

(1) **A** is false but **R** is true.
(2) Both **A** and **R** are true and R is the correct explanation of **A**.
(3) Both **A** and **R** are true but **R** is NOT the correct explanation of **A**.
(4) **A** is true but **R** is false.

**147** Match **List I** with **List II** :

| | **List I** | | **List II** |
|---|---|---|---|
| A. | M Phase | I. | Proteins are synthesized |
| B. | $G_2$ Phase | II. | Inactive phase |
| C. | Quiescent stage | III. | Interval between mitosis and initiation of DNA replication |
| D. | $G_1$ Phase | IV. | Equational division |

Choose the correct answer from the options given below :

(1) A-II, B-IV, C-I, D-III
(2) A-III, B-II, C-IV, D-I
(3) A-IV, B-II, C-I, D-III
(4) A-IV, B-I, C-II, D-III

**148** Melonate inhibits the growth of pathogenic bacteria by inhibiting the activity of

(1) Dinitrogenase
(2) Succinic dehydrogenase
(3) Amylase
(4) Lipase

**149** Which of the following combinations is required for chemiosmosis?

(1) proton pump, electron gradient, NADP synthase
(2) membrane, proton pump, proton gradient, ATP synthase
(3) membrane, proton pump, proton gradient, NADP synthase
(4) proton pump, electron gradient, ATP synthase

**150** Match **List I** with **List II** :

| | **List I** | | **List II** |
|---|---|---|---|
| A. | Cohesion | I. | More attraction in liquid phase |
| B. | Adhesion | II. | Mutual attraction among water molecules |
| C. | Surface tension | III. | Water loss in liquid phase |
| D. | Guttation | IV. | Attraction towards polar surfaces |

Choose the **correct** answer from the options given below :

(1) A-II, B-I, C-IV, D-III
(2) A-II, B-IV, C-I, D-III
(3) A-IV, B-III, C-II, D-I
(4) A-III, B-I, C-IV, D-II



collegedunia.com
India's largest Student Review Platform

## Zoology : Section-A (Q. No. 151 to 185)

**151** Broad palm with single palm crease is visible in a person suffering from-
(1) Thalassemia
(2) Down's syndrome
(3) Turner's syndrome
(4) Klinefelter's syndrome

**152** Given below are two statements:
**Statement I:** Low temperature preserves the enzyme in a temporarily inactive state whereas high temperature destroys enzymatic activity because proteins are denatured by heat.
**Statement II:** When the inhibitor closely resembles the substrate in its molecular structure and inhibits the activity of the enzyme, it is known as competitive inhibitor.
In the light of the above statements, choose the **correct** answer from the options given below:
(1) **Statement I** is false but **Statement II** is true.
(2) Both **Statement I** and **Statement II** are true.
(3) Both **Statement I** and **Statement II** are false.
(4) **Statement I** is true but **Statement II** is false.

**153** Which one of the following common sexually transmitted diseases is completely curable when detected early and treated properly?
(1) HIV Infection (2) Genital herpes
(3) Gonorrhoea (4) Hepatitis-B

**154** Given below are two statements:
**Statement I:** Electrostatic precipitator is most widely used in thermal power plant.
**Statement II:** Electrostatic precipitator in thermal power plant removes ionising radiations
In the light of the above statements, choose the ***most appropriate*** answer from the options given below:
(1) **Statement I** incorrect but **Statement II** is correct.
(2) Both **Statement I** and **Statement II** are correct.
(3) Both **Statement I** and **Statement II** are incorrect.
(4) **Statement I** is correct but **Statement II** is incorrect.

**155** Given below are two statements:
**Statement I:** Vas deferens receives a duct from seminal vesicle and opens into urethra as the ejaculatory duct.
**Statement II:** The cavity of the cervix is called cervical canal which along with vagina forms birth canal.
In the light of the above statements, choose the **correct** answer from the options given below:
(1) **Statement I** incorrect but **Statement II** is true.
(2) Both **Statement I** and **Statement II** are true.
(3) Both **Statement I** and **Statement II** are false.
(4) **Statement I** is correct but **Statement II** is false.

**156** Which one of the following symbols represents mating between relatives in human pedigree analysis?

(1) 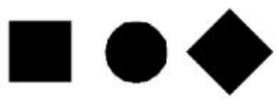
(2) 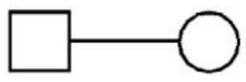
(3) 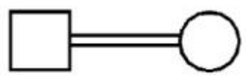
(4) 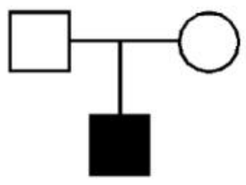

**157** Match **List I** with **List II**.

| | **List I** | | **List II** |
|---|---|---|---|
| A. | *Taenia* | I. | Nephridia |
| B. | *Paramoecium* | II. | Contractile vacuole |
| C. | *Periplaneta* | III. | Flame cells |
| D. | *Pheretima* | IV. | Urecose gland |

Choose the **correct** answer from the options give below:
(1) A-II, B-I, C-IV, D-III
(2) A-I, B-II, C-III, D-IV
(3) A-I, B-II, C-IV, D-III
(4) A-III, B-II, C-IV, D-I



collegedunia.com
India's largest Student Review Platform

**158** Given below are two statements:
**Statement I:** In prokaryotes, the positively charged DNA is held with some negatively charged proteins in a region called nucleoid.
**Statement II:** In eukaryotes, the negatively charged DNA is wrapped around the positively charged histone octamer to form nucleosome.
In the light of the above statements, choose the **correct** answer from the options given below:
(1) **Statement I** incorrect but **Statement II** is true.
(2) Both **Statement I** and **Statement II** are true.
(3) Both **Statement I** and **Statement II** are false.
(4) **Statement I** is correct but **Statement II** is false.

**159** Which of the following functions is carried out by cytoskeleton in a cell?
(1) Transportation
(2) Nuclear division
(3) Protein synthesis
(4) Motility

**160** Given below are two statements:
**Statement I:** Ligaments are dense irregular tissue.
**Statement II:** Cartilage is dense regular tissue.
In the light of the above statements, choose the **correct** answer from the options given below:
(1) **Statement I** is false but **Statement II** is true.
(2) Both **Statement I** and **Statement II** are true.
(3) Both **Statement I** and **Statement II** are false.
(4) **Statement I** is true but **Statement II** is false.

**161** Which of the following are NOT considered as the part of endomembrane system?
A. Mitochondria B. Endoplasmic Reticulum
C. Chloroplasts D. Golgi complex
E. Peroxisomes
Choose the **most appropriate** answer from the options given below:
(1) A, D and E only
(2) B and D only
(3) A, C and E only
(4) A and D only

**162** Given below are two statements: one is labelled as **Assertion A** and the other is labelled as **Reason R.**

**Assertion A:** Amniocentesis for sex determination is one of the strategies of Reproductive and Child Health Care Programme.

**Reason R:** Ban on amniocentesis checks increasing menace of female foeticide.

In the light of the above statements, choose the **correct** answer from the options given below:

(1) **A** is false but **R** is true.

(2) Both **A** and **R** are true and **R** is the correct explanation of **A**.

(3) Both **A** and **R** are true and **R** is NOT the correct explanation of **A**.

(4) **A** is true but **R** is false.

**163** Given below are statements: one is labelled as **Assertion A** and the other is labelled as **Reason R.**

**Assertion A:** Nephrons are of two types: Cortical & Juxta medullary, based on their relative position in cortex and medulla.

**Reason R:** Juxta medullary nephrons have short loop of Henle whereas, cortical nephrons have longer loop of Henle.

In the light of the above statements, choose the **correct** answer from the options given below:

(1) **A** is false but **R** is true.

(2) Both **A** and **R** are true and **R** is the correct explanation of **A**.

(3) Both **A** and **R** are true but **R** is NOT the correct explanation of **A**.

(4) **A** is true but **R** is false.



collegedunia.com
India's largest Student Review Platform

**164** Match **List I** with **List II**.

| **List I (Type of Joint)** | **List II (Found between)** |
|---|---|
| A. Cartilaginous Joint | I. Between flat skull bones |
| B. Ball and Socket Joint | II. Between adjacent vertebrae in vertebral column |
| C. Fibrous Joint | III. Between carpal and metacarpal of thumb |
| D. Saddle Joint | IV. Between Humerus and Pectoral girdle |

Choose the **correct** answer from the options given below:
(1) A-II, B-IV, C-III, D-I
(2) A-III, B-I, C-II, D-IV
(3) A-II, B-IV, C-I, D-III
(4) A-I, B-IV, C-III, D-II

**165** Vital capacity of lung is _____.
(1) IRV + ERV + TV
(2) IRV + ERV
(3) IRV + ERV + TV + RV
(4) IRV + ERV + TV – RV

**166** Match **List I** with **List II**.

| **List I** | **List II** |
|---|---|
| A. Ringworm | I. *Haemophilus influenzae* |
| B. Filariasis | II. *Trichophyton* |
| C. Malaria | III. *Wuchereria bancrofti* |
| D. Pneumonia | IV. *Plasmodium vivax* |

Choose the **correct** answer from the options given below:
(1) A-III, B-II, C-IV, D-I
(2) A-II, B-III, C-IV, D-I
(3) A-II, B-III, C-I, D-IV
(4) A-III, B-II, C-I, D-IV

**167** In which blood corpuscles, the HIV undergoes replication and produces progeny viruses?
(1) Eosinophils (2) $T_H$ cells
(3) B-lymphocytes (4) Basophils

**168** Match **List I** with **List II**.

| **List I** | **List II** |
|---|---|
| A. Gene 'a' | I. β-galactosidase |
| B. Gene 'y' | II. Transacetylase |
| C. Gene 'i' | III. Permease |
| D. Gene 'z' | IV. Repressor protein |

Choose the **correct** answer from the options given below:
(1) A-III, B-I, C-IV, D-II
(2) A-II, B-I, C-IV, D-III
(3) A-II, B-III, C-IV, D-I
(4) A-III, B-IV, C-I, D-II

**169** Match **List I** with **List II** with respect to human eye.

| **List I** | **List II** |
|---|---|
| A. Fovea | I. Visible coloured portion of eye that regulates diameter of pupil. |
| B. Iris | II. External layer of eye formed of dense connective tissue. |
| C. Blind spot | III. Point of greatest visual acuity or resolution. |
| D. Sclera | IV. Point where optic nerve leaves the eyeball and photoreceptor cells are absent. |

Choose the **correct** answer from the options given below:
(1) A-II, B-I, C-III, D-IV
(2) A-III, B-I, C-IV, D-II
(3) A-IV, B-III, C-II, D-I
(4) A-I, B-IV, C-III, D-II

**170** Select the correct group/set of Australian Marsupials exhibiting adaptive radiation.
(1) Lemur, Anteater, Wolf
(2) Tasmanian wolf, Bobcat, Marsupial mole
(3) Numbat, Spotted cuscus, Flying phalanger
(4) Mole, Flying squirrel, Tasmanian tiger cat



collegedunia.com
India's largest Student Review Platform

**171** Which of the following statements are correct regarding female reproductive cycle?

A. In non-primate mammals cyclical changes during reproduction are called oestrus cycle.

B. First menstrual cycle begins at puberty and is called menopause.

C. Lack of menstruation may be indicative of pregnancy.

D. Cyclic menstruation extends between menarche and menopause.

Choose the **most appropriate** answer from the options given below:

(1) A, C and D only
(2) A and D only
(3) A and B only
(4) A, B and C only

**172** Given below are two statements: one is labelled as **Assertion A** and the other is labelled as **Reason R.**

**Assertion A:** Endometrium is necessary for implantation of blastocyst.

**Reason R:** In the absence of fertilization, the corpus luteum degenerates that causes disintegration of endometrium.

In the light of the above statements, choose the **correct** answer from the options given below:

(1) **A** is false but **R** is true.
(2) Both **A** and **R** are true and **R** is the correct explanation of **A**.
(3) Both **A** and **R** are true but **R** is NOT the correct explanation of **A**.
(4) **A** is true but **R** is false.

**173** Match **List I** with **List II**.

| | **List I** | | **List II** |
|---|---|---|---|
| A. | Heroin | I. | Effect on cardiovascular system |
| B. | Marijuana | II. | Slow down body function |
| C. | Cocaine | III. | Painkiller |
| D. | Morphine | IV. | Interfere with transport of dopamine |

Choose the **correct** answer from the options given below:

(1) A-III, B-IV, C-I, D-II
(2) A-II, B-I, C-IV, D-III
(3) A-I, B-II, C-III, D-IV
(4) A-IV, B-III, C-II, D-I

**174** Which of the following is not a cloning vector?

(1) Probe (2) BAC
(3) YAC (4) pBR322

**175** Which of the following statements is correct?

(1) Algal Bloom decreases fish mortality
(2) Eutrophication refers to increase in domestic sewage and waste water in lakes.
(3) Biomagnification refers to increase in concentration of the toxicant at successive trophic levels.
(4) Presence of large amount of nutrients in water restricts 'Algal Bloom'

**176** Which one of the following techniques does not serve the purpose of early diagnosis of a disease for its early treatment?

(1) Enzyme Linked Immuno-Sorbent Assay (ELISA) technique
(2) Recombinant DNA Technology
(3) Serum and Urine analysis
(4) Polymerase Chain Reaction (PCR) technique

**177** Given below are two statements:

**Statement I:** RNA mutates at a faster rate.

**Statement II:** Viruses having RNA genome and shorter life span mutate and evolve faster.

In the light of the above statements, choose the **correct** answer from the options given below:

(1) **Statement I** false but **Statement II** is true.
(2) Both **Statement I** and **Statement II** are true.
(3) Both **Statement I** and **Statement II** are false.
(4) **Statement I** is true but **Statement II** is false.



collegedunia.com
India's largest Student Review Platform

**178** Match **List I** with **List II**.

| | **List I** | | **List II** |
|---|---|---|---|
| A. | CCK | I. | Kidney |
| B. | GIP | II. | Heart |
| C. | ANF | III. | Gastric gland |
| D. | ADH | IV. | Pancreas |

Choose the **correct** answer from the options given below:

(1) A-IV, B-II, C-III, D-I
(2) A-IV, B-III, C-II, D-I
(3) A-III, B-II, C-IV, D-I
(4) A-II, B-IV, C-I, D-III

**179** Match **List I** with **List II**.

| | **List I (Cells)** | | **List II (Secretion)** |
|---|---|---|---|
| A. | Peptic cells | I. | Mucus |
| B. | Goblet cells | II. | Bile juice |
| C. | Oxyntic cells | III. | Proenzyme pepsinogen |
| D. | Hepatic cells | IV. | HCl and intrinsic factor for absorption of vitamin $B_{12}$ |

Choose the **correct** answer from the options given below:

(1) A-II, B-IV, C-I, D-III
(2) A-IV, B-III, C-II, D-I
(3) A-II, B-I, C-III, D-IV
(4) A-III, B-I, C-IV, D-II

**180** Given below are two statements:

**Statement I:** A protein is imagined as a line, the left end represented by first amino acid (C-terminal) and the right end represented by last amino acid (N-terminal)

**Statement II:** Adult human haemoglobin, consists of 4 subunits (two subunits of $\alpha$ type and two subunits of $\beta$ type.)

In the light of the above statements, choose the **correct** answer from the options given below:

(1) **Statement I** is false but **Statement II** is true.
(2) Both **Statement I** and **Statement II** are true.
(3) Both **Statement I** and **Statement II** are false.
(4) **Statement I** is true but **Statement II** is false.

**181** Match **List I** with **List II**.

| | **List I (Interacting species)** | | **List II (Name of Interaction)** |
|---|---|---|---|
| A. | A Leopard and a Lion in a forest/ grassland | I. | Competition |
| B. | A Cuckoo laying egg in a Crow's nest | II. | Brood parasitism |
| C. | Fungi and root of a higher plant in Mycorrtizae | III. | Mutualism |
| D. | A cattle egret and a Cattle in a field | IV. | Commensalism |

Choose the **correct** answer from the options given below:

(1) A-II, B-III, C-I, D-IV
(2) A-I, B-II, C-III, D-IV
(3) A-I, B-II, C-IV, D-III
(4) A-III, B-IV, C-I, D-II

**182** Once the undigested and unabsorbed substances enter the caecum, their backflow is prevented by-

(1) Pyloric sphincter
(2) Sphincter of Oddi
(3) Ileo - caecal valve
(4) Gastro - oesophageal sphincter



collegedunia.com
India's largest Student Review Platform

**183** Match **List I** with **List II**.

| List I | | List II | |
|---|---|---|---|
| A. | P - wave | I. | Beginning of systole |
| B. | Q - wave | II. | Repolarisation of ventricles |
| C. | QRS complex | III. | Depolarisation of atria |
| D. | T - wave | IV. | Depolarisation of ventricles |

Choose the **correct** answer from the options given below:

(1) A-I, B-II, C-III, D-IV

(2) A-III, B-I, C-IV, D-II

(3) A-IV, B-III, C-II, D-I

(4) A-II, B-IV, C-I, D-III

**184** Radial symmetry is NOT found in adults of phylum _____.

(1) Echinodermata

(2) Ctenophora

(3) Hemichordata

(4) Coelenterata

**185** Match **List I** with **List II**.

| List I | | List II | |
|---|---|---|---|
| A. | Vasectomy | I. | Oral method |
| B. | Coitus interruptus | II. | Barrier method |
| C. | Cervical caps | III. | Surgical method |
| D. | Saheli | IV. | Natural method |

Choose the **correct** answer from the options given below:

(1) A-IV, B-II, C-I, D-III

(2) A-III, B-I, C-IV, D-II

(3) A-III, B-IV, C-II, D-I

(4) A-II, B-III, C-I, D-IV

**186** Which of the following statements are correct ?

A. Basophils are most abundant cells of the total WBCs

B. Basophils secrete histamine, serotonin and heparin

C. Basophils are involved in inflammatory response

D. Basophils have kidney shaped nucleus

E. Basophils are agranulocytes

Choose the **correct** answer from the options given below:

(1) A and B only (2) D and E only

(3) C and E only (4) B and C only

**187** Select the correct statements.

A. Tetrad formation is seen during Leptotene.

B. During Anaphase, the centromeres split and chromatids separate.

C. Terminalization takes place during Pachytene.

D. Nucleolus, Golgi complex and ER are reformed during Telophase.

E. Crossing over takes place between sister chromatids of homologous chromosome.

Choose the **correct** answer from the options given below:

(1) B and E only (2) A and C only

(3) B and D only (4) A, C and E only

**188** Select the correct statements with reference to chordates.

A. Presence of a mid-dorsal, solid and double nerve cord.

B. Presence of closed circulatory system.

C. Presence of paired pharyngeal gillslits.

D. Presence of dorsal heart

E. Triploblastic pseudocoelomate animals.

Choose the **correct** answer from the options given below:

(1) C, D and E only

(2) A, C and D only

(3) B and C only

(4) B, D and E only



collegedunia.com
India's largest Student Review Platform

**189** Which of the following statements are correct regarding skeletal muscle?

A. Muscle bundles are held together by collagenous connective tissue layer called fascicle.

B. Sarcoplasmic reticulum of muscle fibre is a store house of calcium ions.

C. Striated appearance of skeletal muscle fibre is due to distribution pattern of actin and myosin proteins.

D. M line is considered as functional unit of contraction called sarcomere.

Choose the ***most appropriate*** answer from the options given below:

(1) C and D only

(2) A, B and C only

(3) B and C only

(4) A, C and D only

**190** Given below are two statements:

**Statement I:** During $G_0$ phase of cell cycle, the cell is metabolically inactive.

**Statement II:** The centrosome undergoes duplication during S phase of interphase.

In the light of the above statements, choose the ***most appropriate*** answer from the options given below:

(1) **Statement I** is incorrect but **Statement II** is correct.

(2) Both **Statement I** and **Statement II** are correct.

(3) Both **Statement I** and **Statement II** are incorrect.

(4) **Statement I** is correct but **Statement II** is incorrect.

**191** Which one of the following is NOT an advantage of inbreeding?

(1) It decreases the productivity of inbred population, after continuous inbreeding.

(2) It decreases homozygosity.

(3) It exposes harmful recessive genes that are eliminated by selection.

(4) Elimination of less desirable genes and accumulation of superior genes takes place due to it.

**192** Which of the following statements are correct?

A. An excessive loss of body fluid from the body switches off osmoreceptors.

B. ADH facilitates water reabsorption to prevent diuresis.

C. ANF causes vasodilation.

D. ADH causes increase in blood pressure.

E. ADH is responsible for decrease in GFR.

Choose the **correct** answer from the options given below:

(1) C, D and E only

(2) A and B only

(3) B, C and D only

(4) A, B and E only

**193** Which of the following are NOT under the control of thyroid hormone?

A. Maintenance of water and electrolyte balance

B. Regulation of basal metabolic rate

C. Normal rhythm of sleep-wake cycle

D. Development of immune system

E. Support the process of R.B.Cs formation

Choose the **correct** answer from the options given below:

(1) D and E only (2) A and D only

(3) B and C only (4) C and D only



collegedunia.com
India's largest Student Review Platform

**194** The parts of human brain that helps in regulation of sexual behaviour, expression of excitement, pleasure, rage, fear etc. are :
(1) Corpus callosum and thalamus
(2) Limbic system & hypothalamus
(3) Corpora quadrigemina & hippocampus
(4) Brain stem & epithalamus

**195** Match **List I** with **List II**.

| | **List I** | | **List II** |
|---|---|---|---|
| A. | Logistic growth | I. | Unlimited resource availability condition |
| B. | Exponential growth | II. | Limited resource availability condition |
| C. | Expanding age pyramid | III. | The percent individuals of pre-reproductive age is largest followed by reproductive and post reproductive age groups |
| D. | Stable age pyramid | IV. | The percent individuals of pre-reproductives and reproductive age group are same |

Choose the **correct** answer from the options given below:
(1) A-II, B-IV, C-III, D-I
(2) A-II, B-I, C-III, D-IV
(3) A-II, B-III, C-I, D-IV
(4) A-II, B-IV, C-I, D-III

**196** Which one of the following is the sequence on corresponding coding strand, if the sequence on mRNA formed is as follows
5' AUCGAUCGAUCGAUCGAUCG AUCG AUCG 3'?
(1) 3' ATCGATCGATCGATCGATCG ATCGATCG 5'
(2) 5' UAGCUAGCUAGCUAGCUA GCUAGC UAGC 3'
(3) 3' UAGCUAGCUAGCUAGCUA GCUAGCUAGC 5'
(4) 5' ATCGATCGATCGATCGATCG ATCGATCG 3'

**197** Which of the following is characteristic feature of cockroach regarding sexual dimorphism ?
(1) Presence of anal cerci
(2) Dark brown body colour and anal cerci
(3) Presence of anal styles
(4) Presence of sclerites

**198** Match **List I** with **List II**.

| | **List I** | | **List II** |
|---|---|---|---|
| A. | Mast cells | I. | Ciliated epithelium |
| B. | Inner surface of bronchiole | II. | Areolar connective tissue |
| C. | Blood | III. | Cuboidal epithelium |
| D. | Tubular parts of nephron | IV. | specialised connective tissue |

Choose the **correct** answer from the options give below:
(1) A-III, B-IV, C-II, D-I
(2) A-I, B-II, C-IV, D-III
(3) A-II, B-III, C-I, D-IV
(4) A-II, B-I, C-IV, D-III

**199** The unique mammalian characteristics are:
(1) pinna, monocondylic skull and mammary glands
(2) hairs, tympanic membrane and mammary glands
(3) hairs, pinna and mammary glands
(4) hairs, pinna and indirect development

**200** In cockroach, excretion is brought about by-
A. Phallic gland B. Urecose gland
C. Nephrocytes D. Fat body
E. Collaterial glands
Choose the **correct** answer from the options given below:
(1) B and D only
(2) A and E only
(3) A, B and E only
(4) B, C and D only



collegedunia.com
India's largest Student Review Platform

## SPACE FOR ROUGH WORK



collegedunia.com
India's largest Student Review Platform

SPACE FOR ROUGH WORK



collegedunia.com
India's largest Student Review Platform